Explain

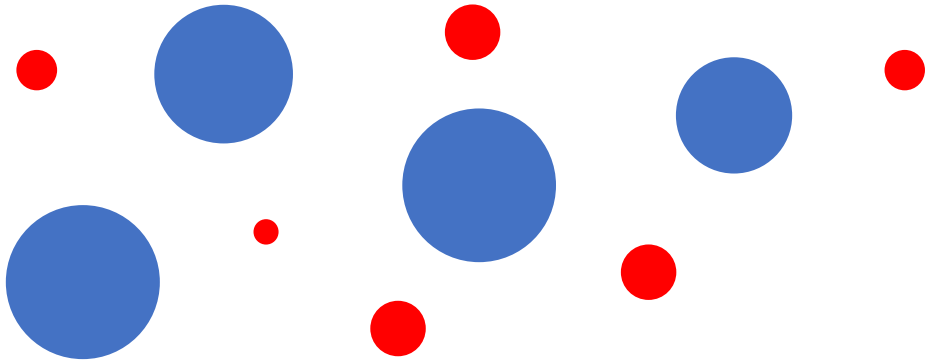

More blue circles or more red circles?

Explain

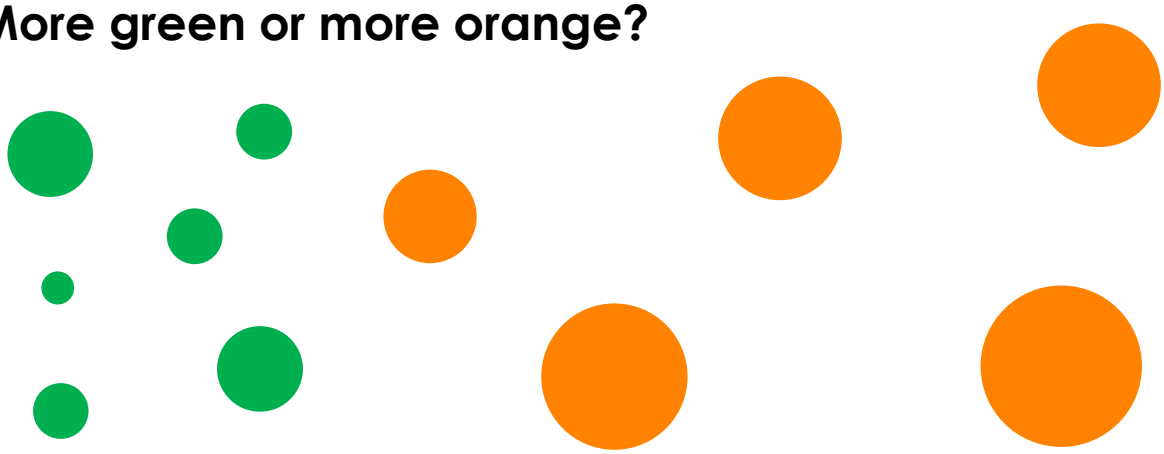

More green or more orange?

Explain

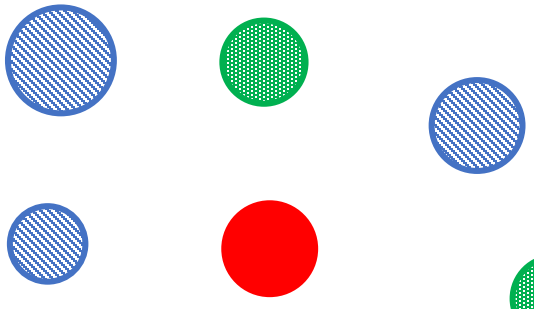

There is less… than…

The smallest circle is…

There is more… than…

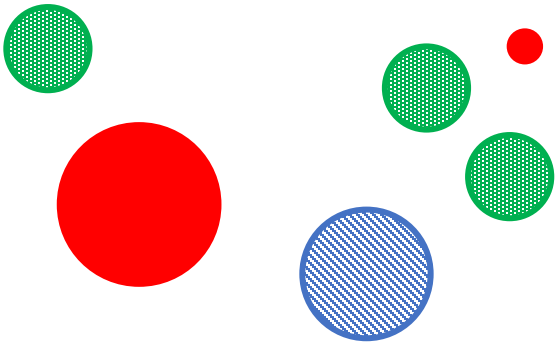

The largest circle is…

Read the Pictures

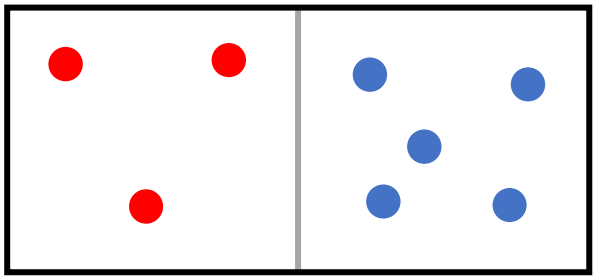

Which is **more circles?**

less more

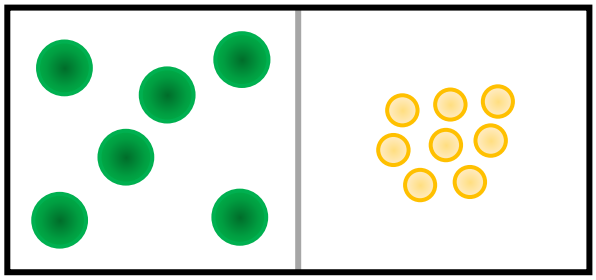

Which is **less circles?**

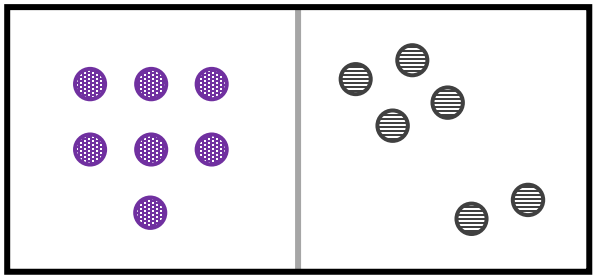

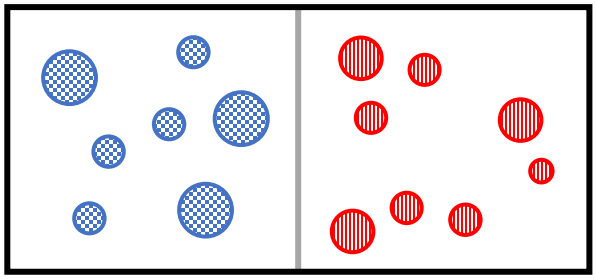

Read the Pictures

Which is **more circles?**

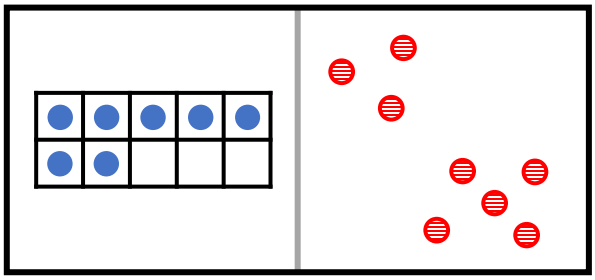

Which is **less circles?**

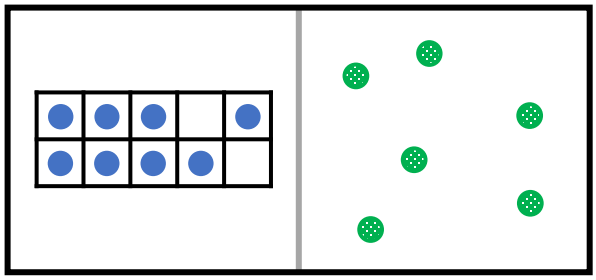

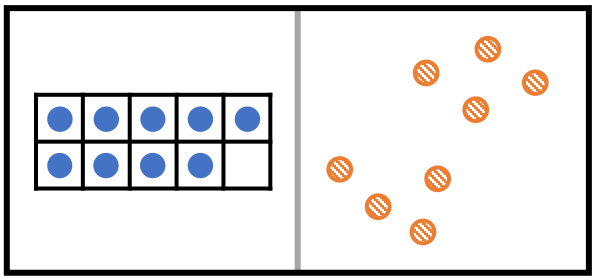

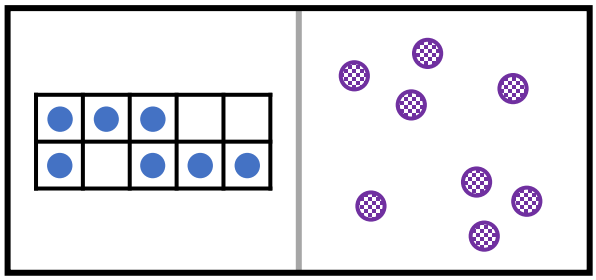

Odd One Out

ten	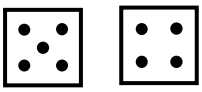	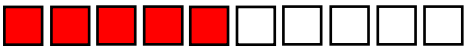
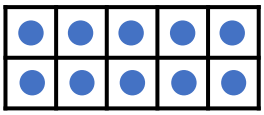	10	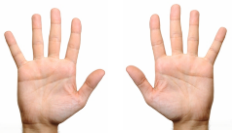

Odd One Out

six	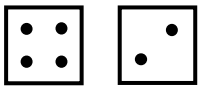	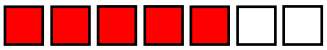
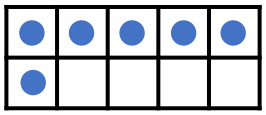	6	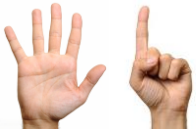

Odd One Out

eight	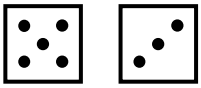	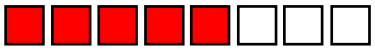
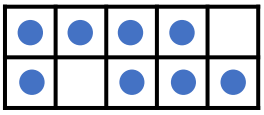	8	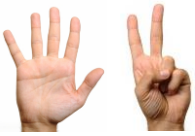

Odd One Out

seven	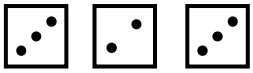	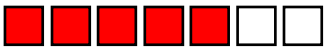
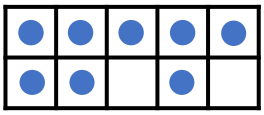	7	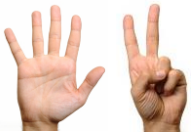

Which Answer?

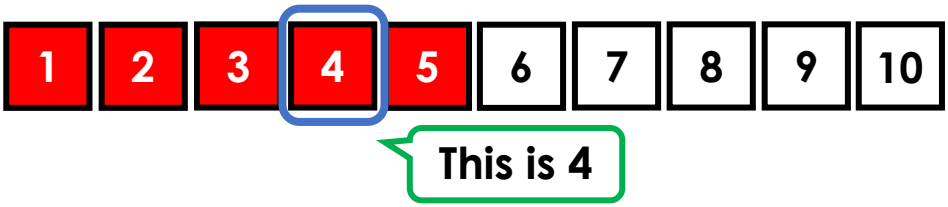

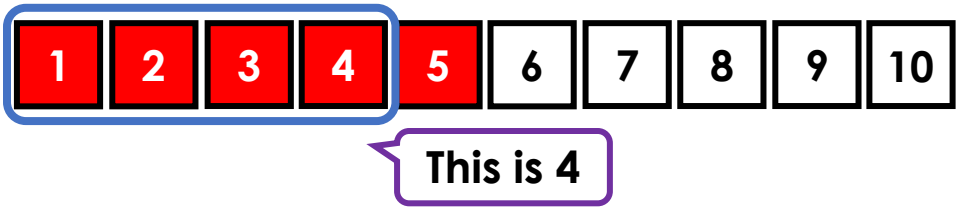

Which Answer?

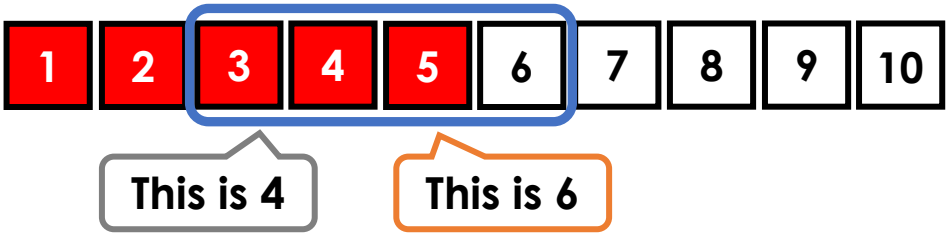

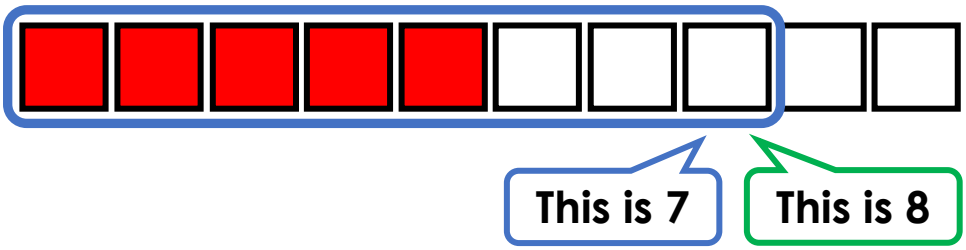

Agree or Disagree?

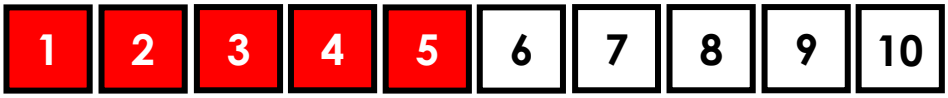

✓ or ✗

6 is more than 4

7 is less than 5

6 is 1 more than 5

9 is 1 less than 8

Correct or Not Correct? ✓ or ✗

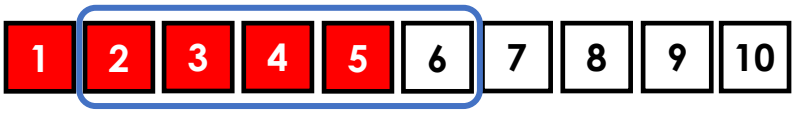

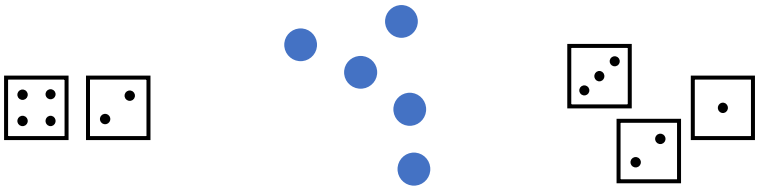

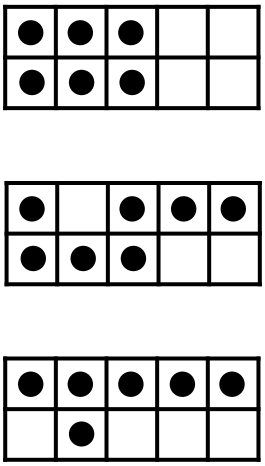

Which pictures show 6?

Correct or Not Correct? ✓ or ✗

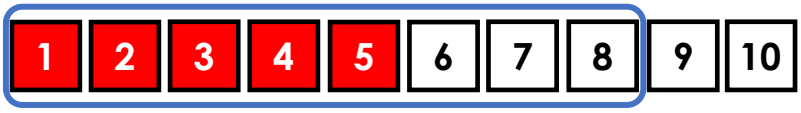

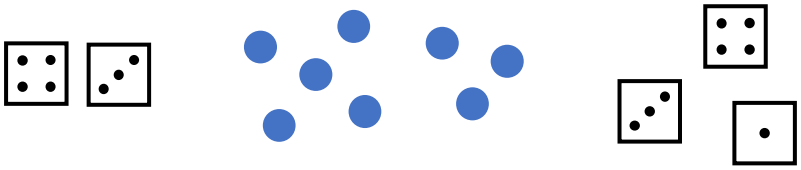

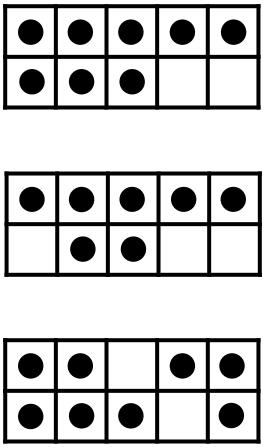

Which pictures show 8?

Different Ways

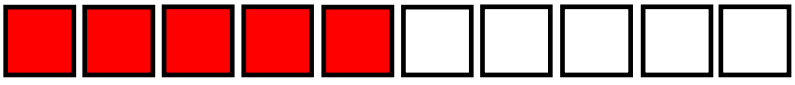

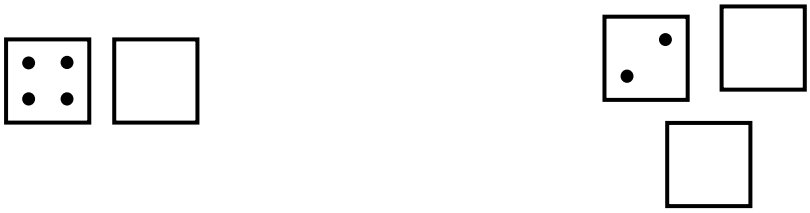

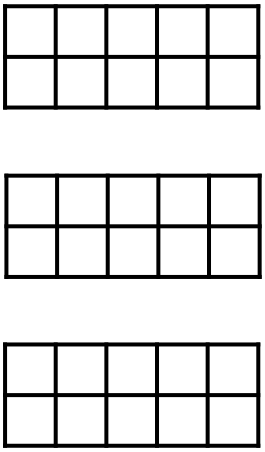

Show 7. Do in different ways.

Different Ways

Fill the gaps.

five	
	8
six	
	9

one
two
three
four
five
six
seven
eight
nine
ten

Different Ways

Fill the gaps.

	6
nine	
	7
five	5
	10

one
two
three
four
five
six
seven
eight
nine
ten

Spot the Pattern

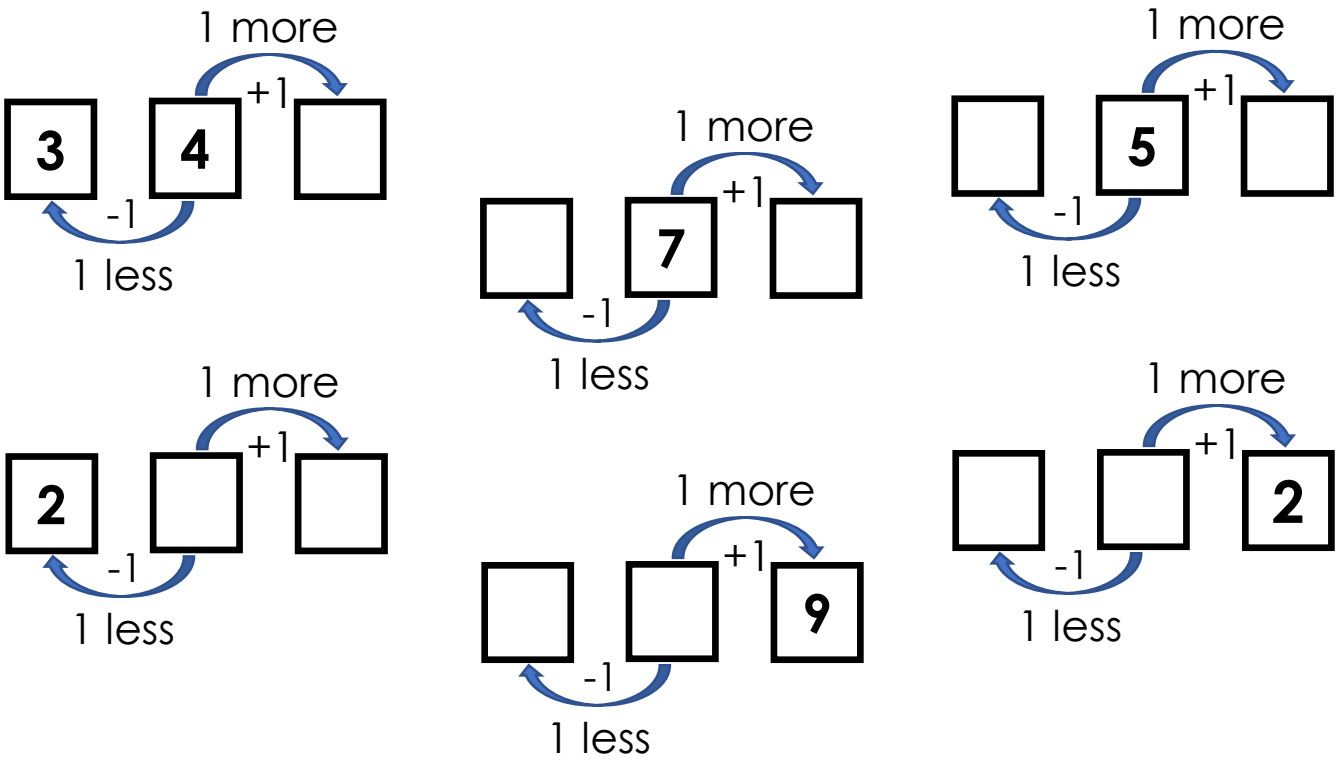

Explain the Mistakes

1	2	3	4	5	6	7	8	9	10

1 less than 8 is 9

5 is 1 more than 6

True or False? ✓ or ✗

6 is 1 more than 7

1 more than 6 is 7

8 is 1 less than 9

1 less than 8 is 7

0 is 1 less than 1

1 more than 0 is 2

Small Difference Questions

1	2	3	4	5	6	7	8	9	10

4 is **1 more** than ☐

4 is **1 less** than ☐

☐ is **1 more** than **4**

☐ is **1 less** than **4**

1 less than **5** is ☐

☐ is **1 more** than **7**

7 is **1 less** than ☐

7 is **1 more** than ☐

☐ is **1 less** than **6**

1 more than **6** is ☐

Small Difference Questions

6 is **1 more** than ☐

4 is **1 less** than ☐

☐ is **1 more** than **9**

☐ is **1 less** than **9**

1 less than **8** is ☐

☐ is **1 more** than **8**

8 is **1 less** than ☐

6 is **1 more** than ☐

☐ is **1 less** than **6**

1 more than **7** is ☐

Different Answers

I think of an odd number.

My number is less than 10.

5 is less than my number.

What could my number be?

Spot the Mistakes

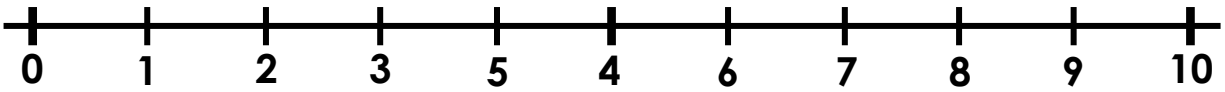

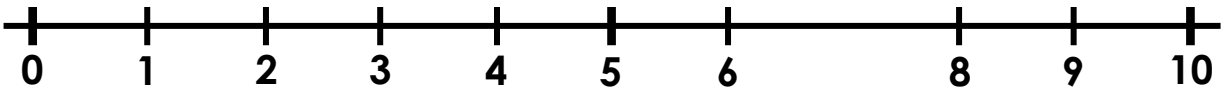

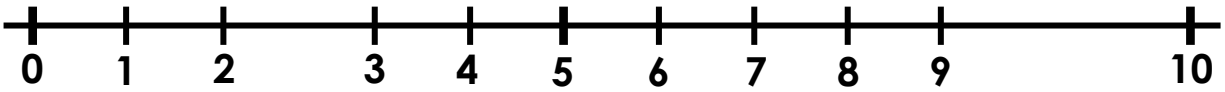

Read the Pictures

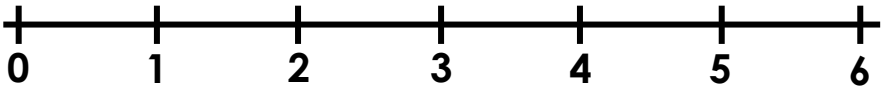

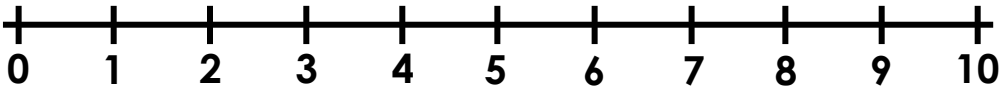

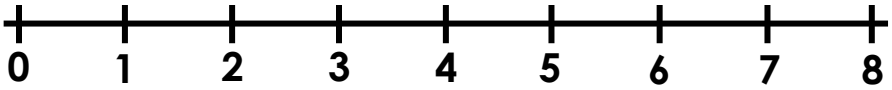

Circle the number that is **half-way.**

Which Answer?

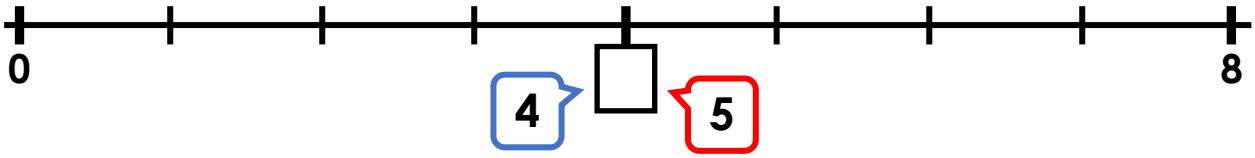

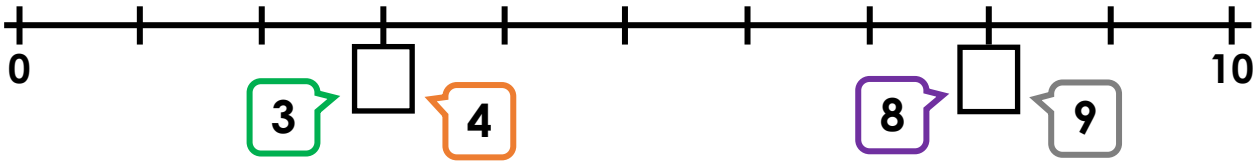

Read the Picture

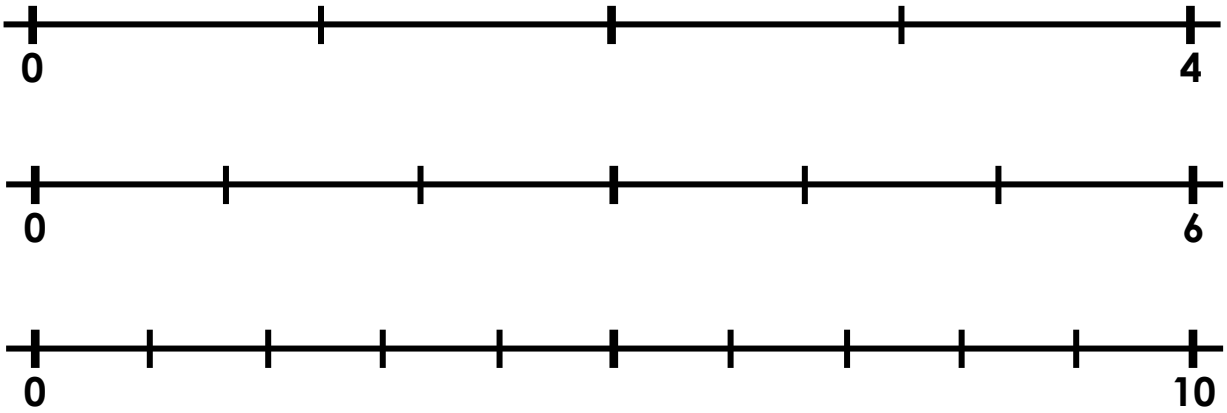

Put **2** on each number line:

What do you notice?

Which Answer?

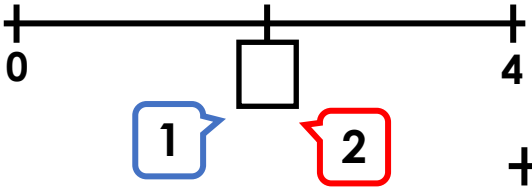

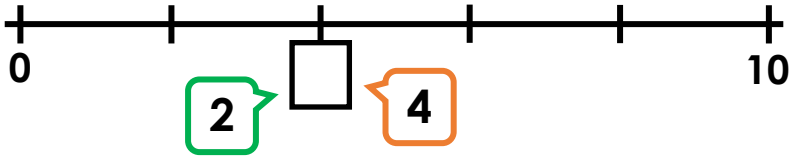

Read the Picture

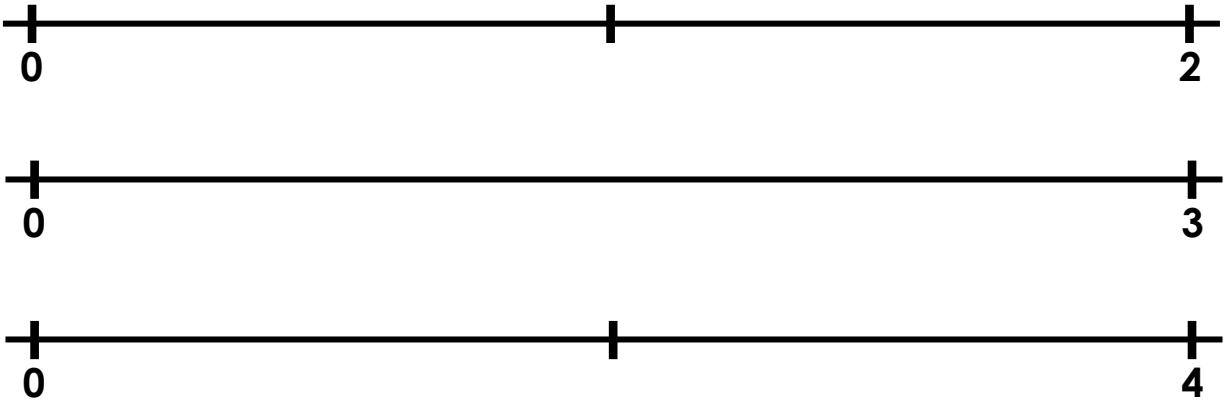

Put **1** on each number line:

What do you notice?

Which Answer?

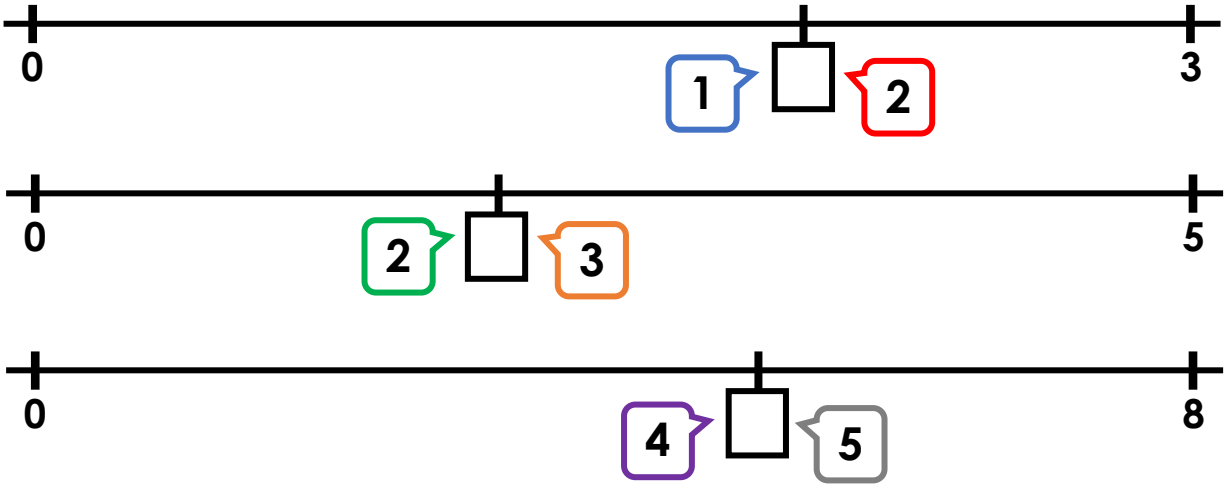

Read the Picture

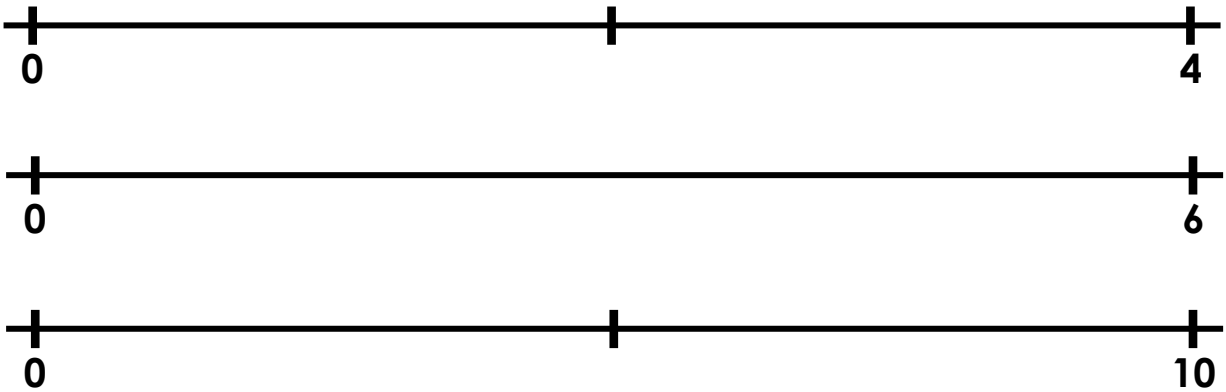

Put **3** on each number line:

Read the Picture

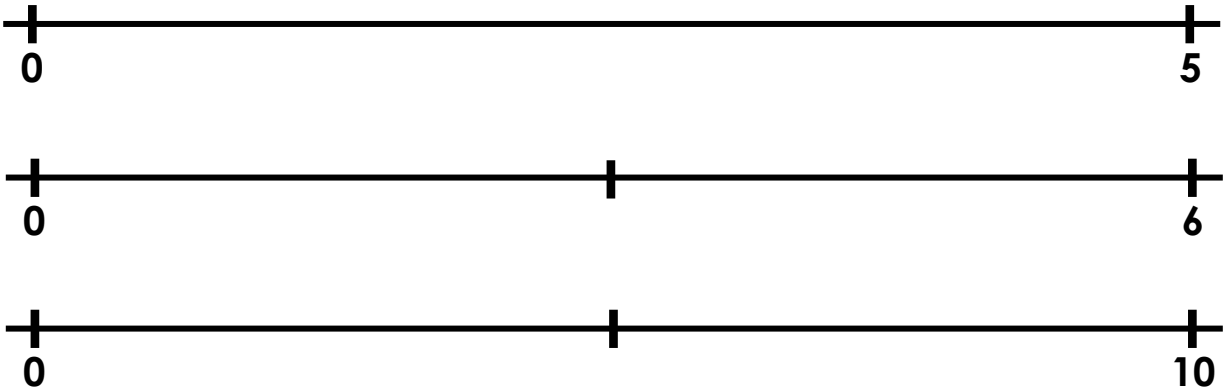

Put **4** on each number line:

Read the Pictures

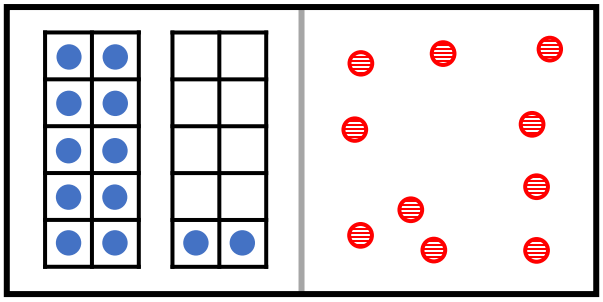

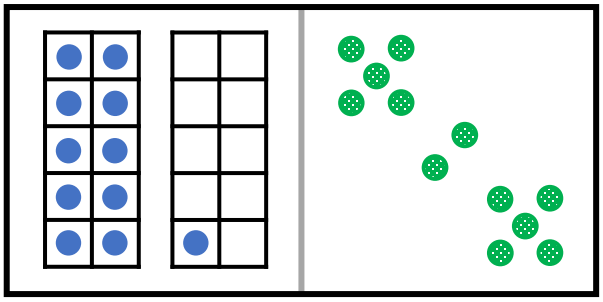

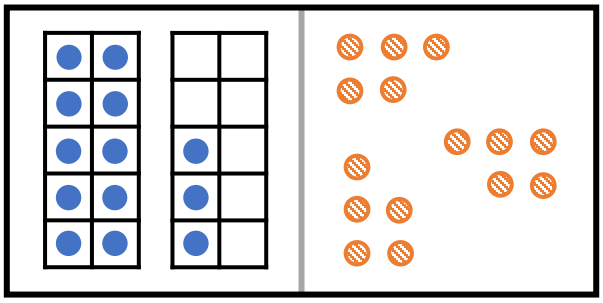

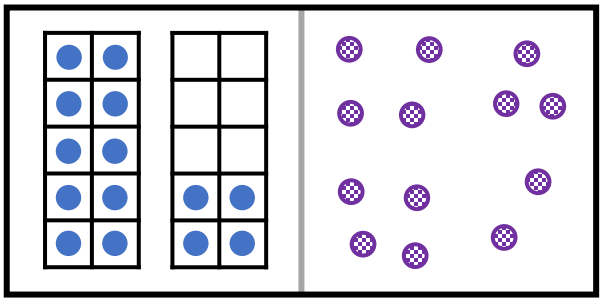

Which is **more circles?** Which is **less circles?**

Read the Pictures

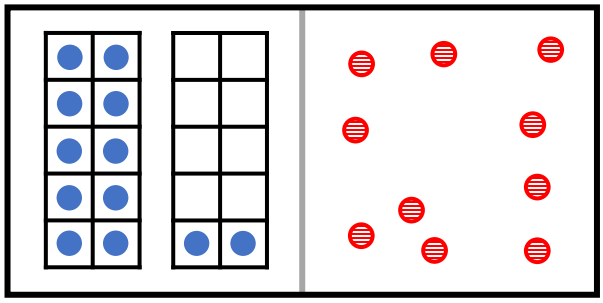

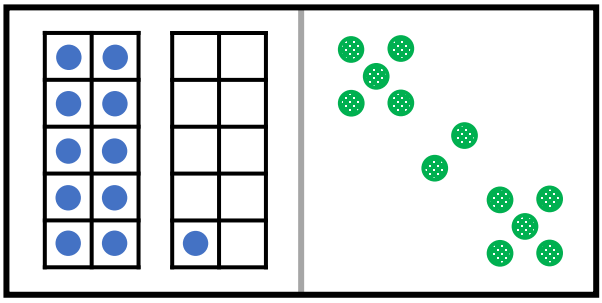

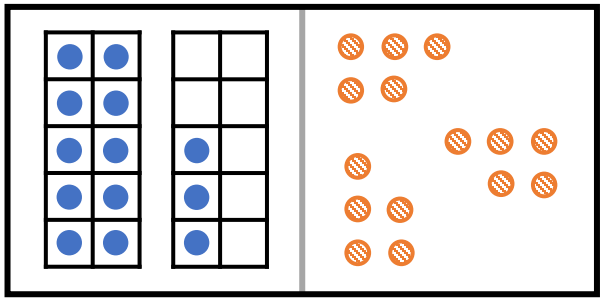

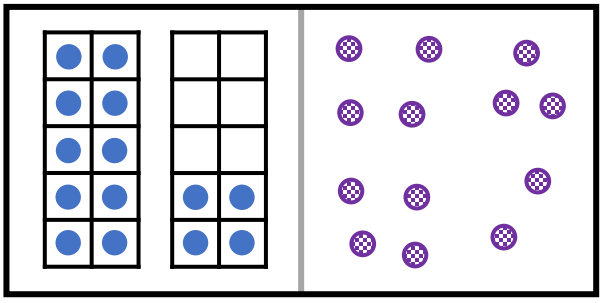

Which is **more circles?** Which is **less circles?**

Different Ways

Fill the gaps.

	13
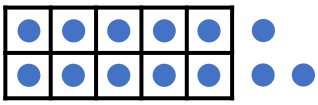	

eleven	
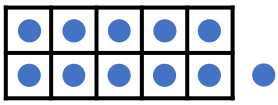	

	15
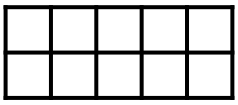	

seventeen	
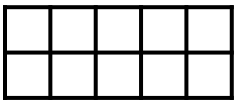	

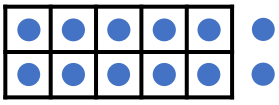	

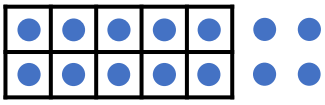	

ten
eleven
twelve
thirteen
fourteen
fifteen
sixteen
seventeen
eighteen
nineteen
twenty

Different Ways

Fill the gaps.

	20
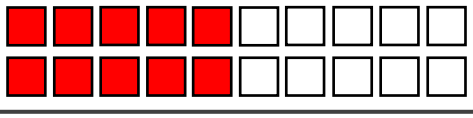	

thirteen	
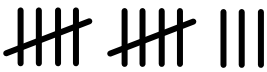	

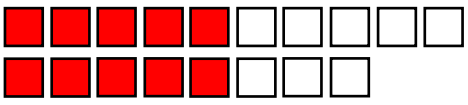	

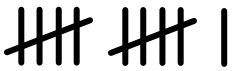	

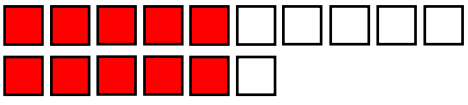	

fifteen	

ten
eleven
twelve
thirteen
fourteen
fifteen
sixteen
seventeen
eighteen
nineteen
twenty

Odd One Out

31	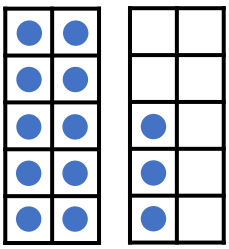	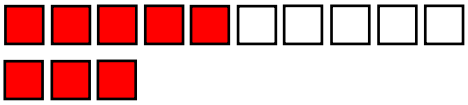
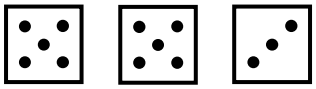		thirteen

Odd One Out

16	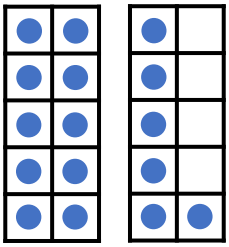	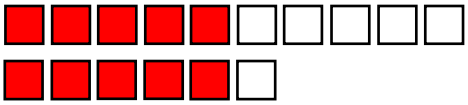
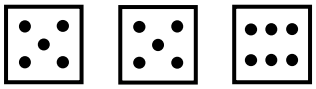		sixty

Odd One Out

12	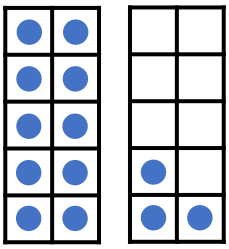	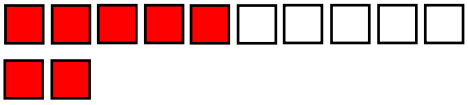
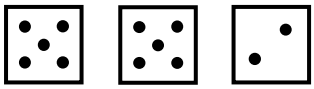		twelve

Odd One Out

15	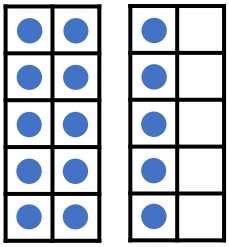	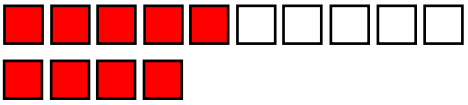
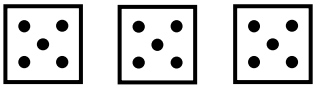		fifteen

Correct or Not Correct? ✓ or ✗

Which pictures show 12?

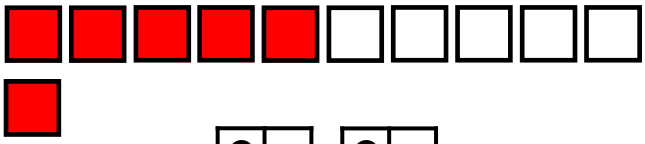

twelve

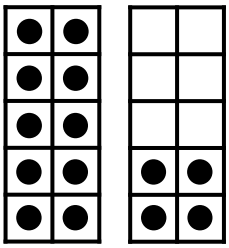

10 + 2

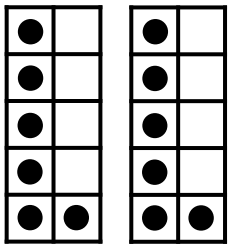

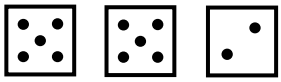

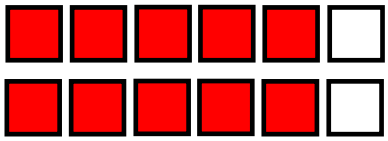

Correct or Not Correct? ✓ or ✗

Which pictures show 14?

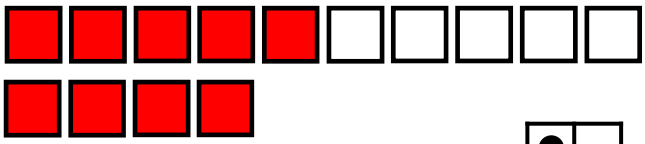

1 + 4

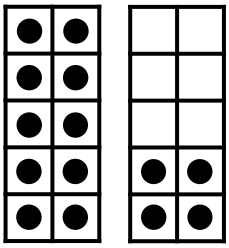

fourteen

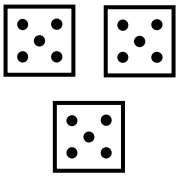

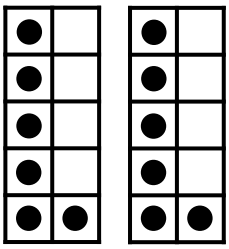

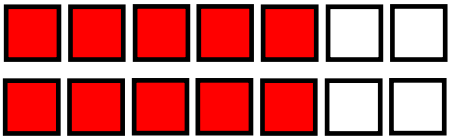

Different Ways

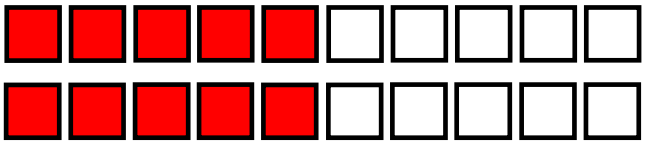

Show 15. Do in different ways.

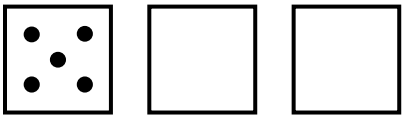

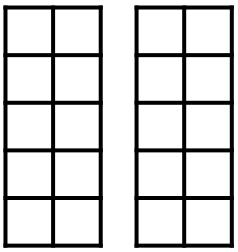

fif_____

10 +

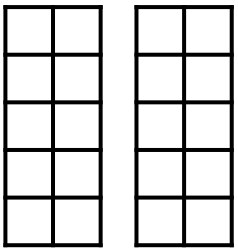

Read the Pictures

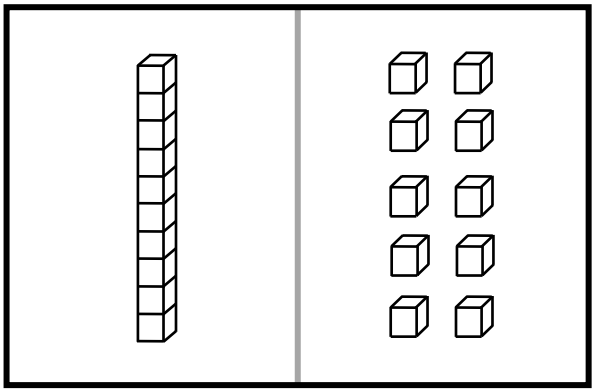

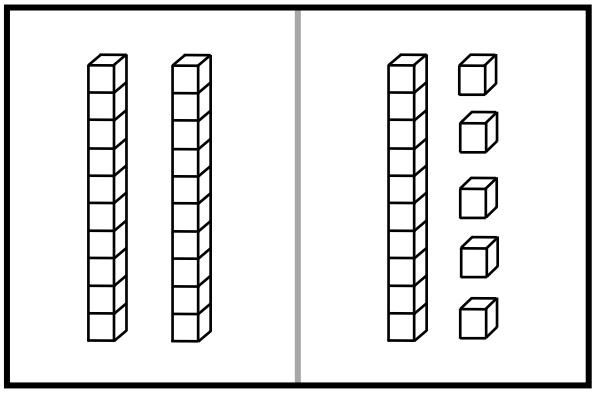

What is **the same?** What is **different?**

Read the Pictures

Which is **more?** Which is **less?**

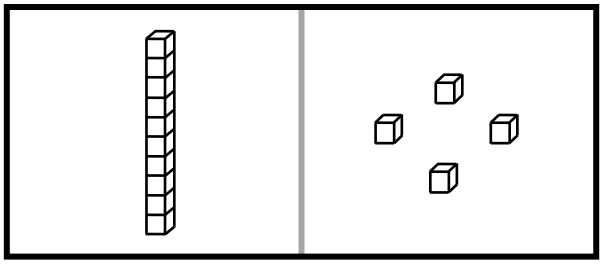

more less

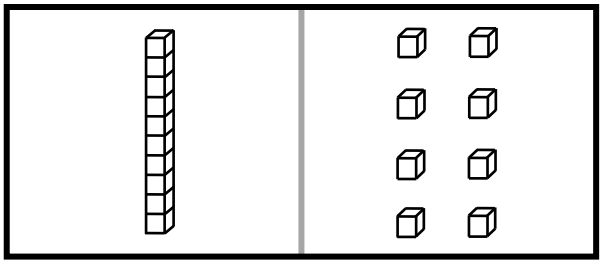

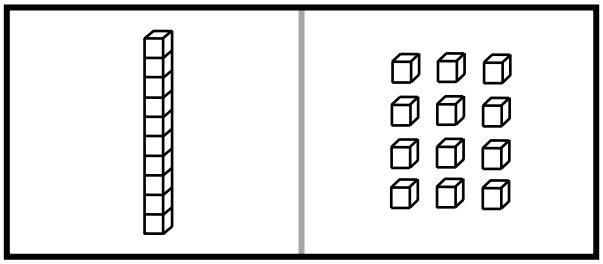

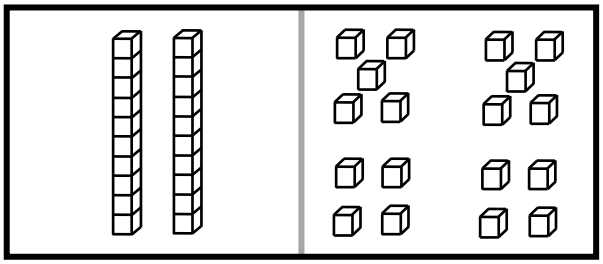

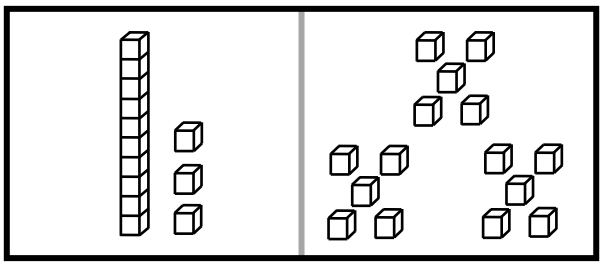

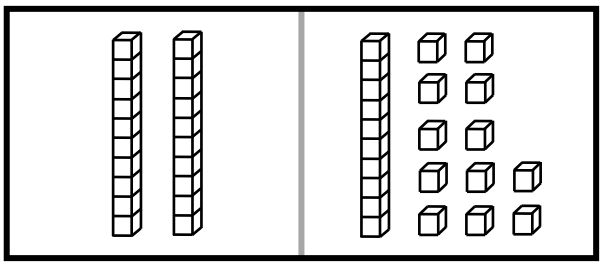

Which Answer?

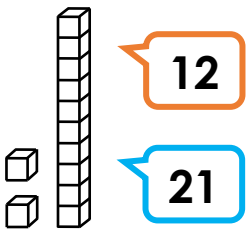

1 + 6

7 16

10 + 6

16 106

91 nineteen 19

Correct or Not Correct? ✓ or ✗

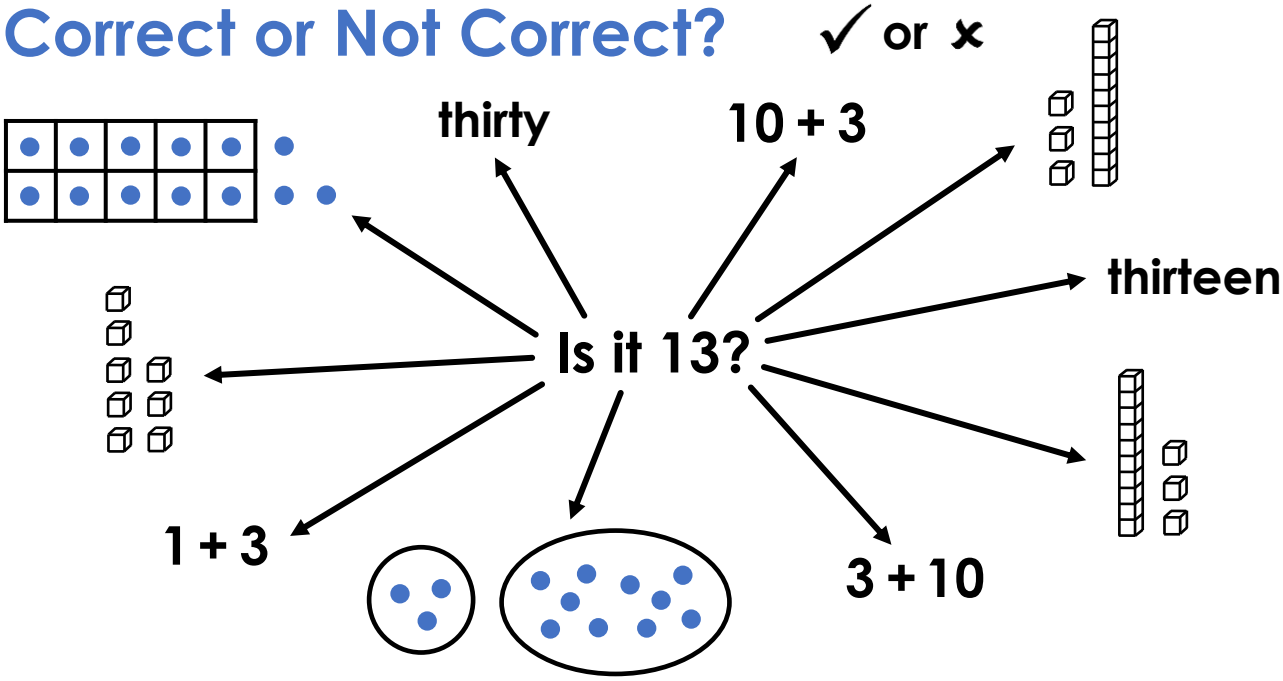

Correct or Not Correct? ✓ or ✗

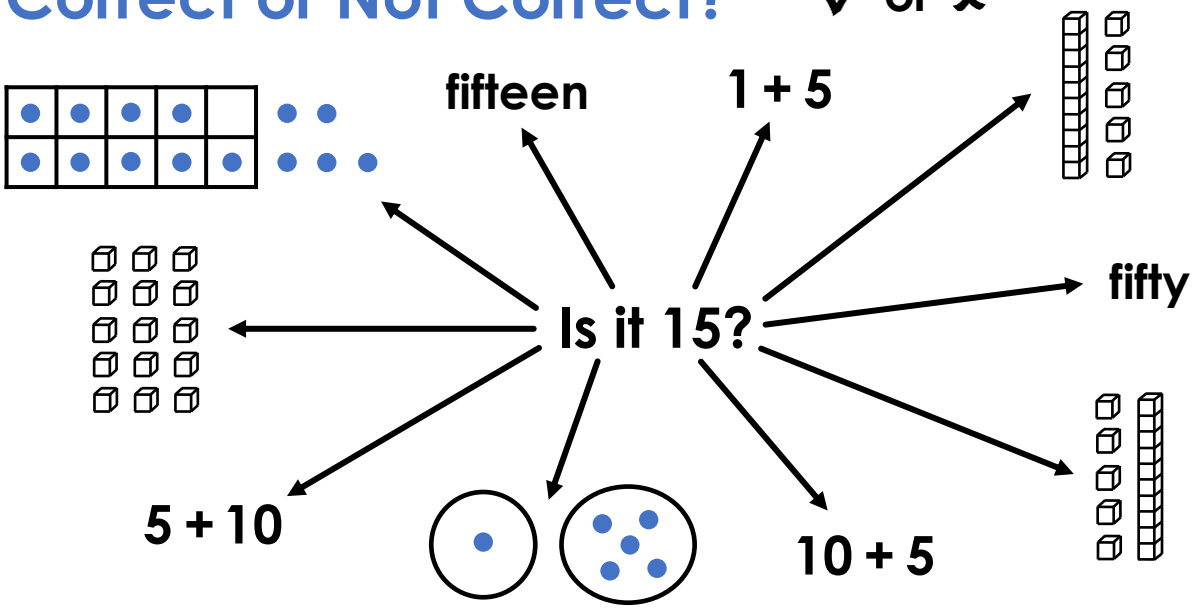

Spot the Pattern

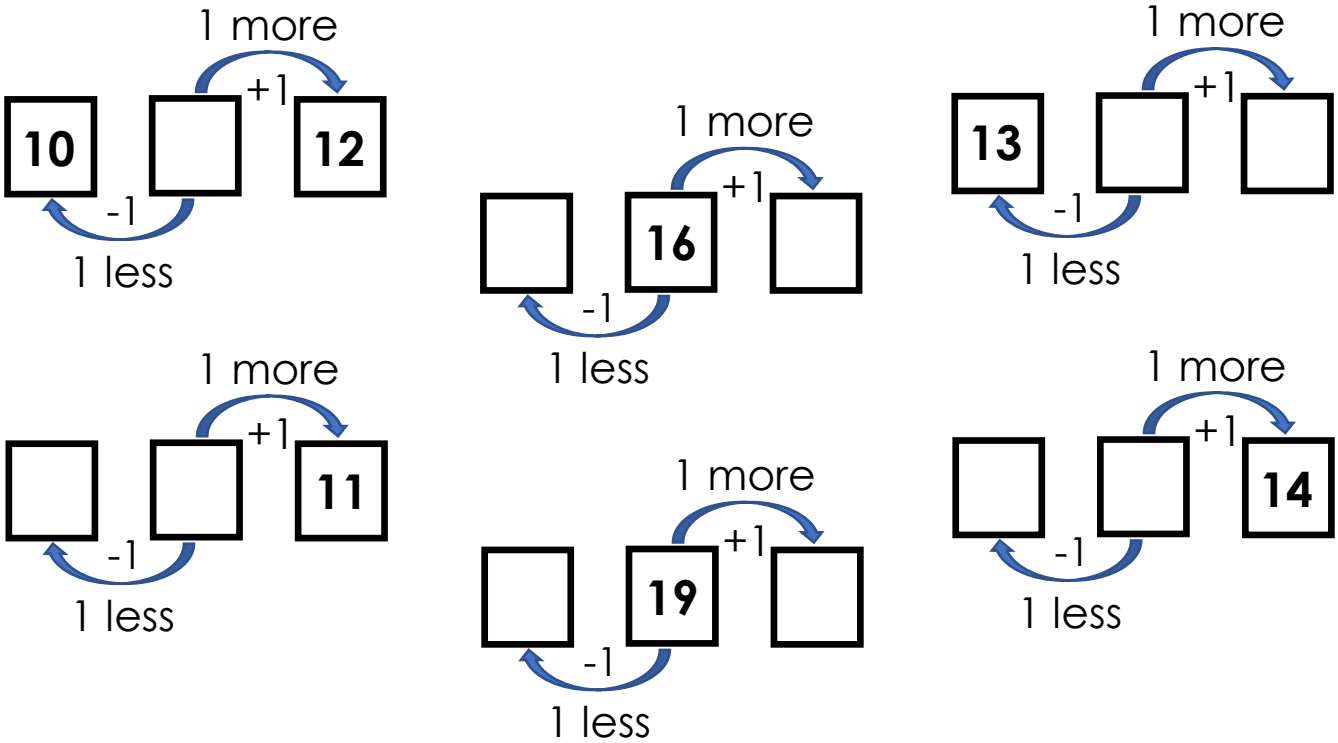

Spot the Mistakes

11, 12, 31, 14, 15

11, 12, 13, 14, 16

20, 18, 17, 16, 15

15, 14, 13, 21, 11, 10

Spot the Patterns

*Fill in the **blue boxes.***

				5			8		
11	12					17			20

1					6				10
	12	13				17			

True or False? ✓ or ✗

1	2	3	4	5	6	7	8	9	10
11	12	13	14	15	16	17	18	19	20

9 is less than 12

14 is more than 15

17 is 1 less than 18

1 less than 12 is 13

14 is 1 less than 15

1 more than 9 is 19

Small Difference Questions

1	2	3	4	5	6	7	8	9	10
11	12	13	14	15	16	17	18	19	20

12 is **1 more** than ☐

12 is **1 less** than ☐

☐ is **1 more** than **11**

☐ is **1 less** than **11**

☐ is **1 more** than **19**

19 is **1 less** than ☐

18 is **1 more** than ☐

☐ is **1 less** than **17**

Small Difference Questions

15 is **1 more** than ☐

13 is **1 less** than ☐

☐ is **1 more** than **13**

☐ is **1 less** than **13**

☐ is **1 more** than **16**

17 is **1 less** than ☐

20 is **1 more** than ☐

☐ is **1 less** than **19**

Read the Pictures ✓ or ✗

Which pictures are **more than 12 and less than 16?**

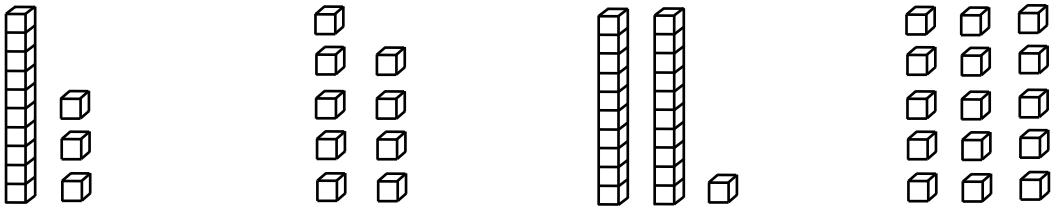

Which pictures are **1 more than 19?**

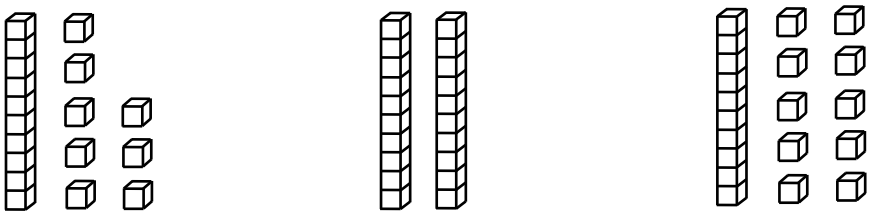

Which pictures are **1 more than 19?**

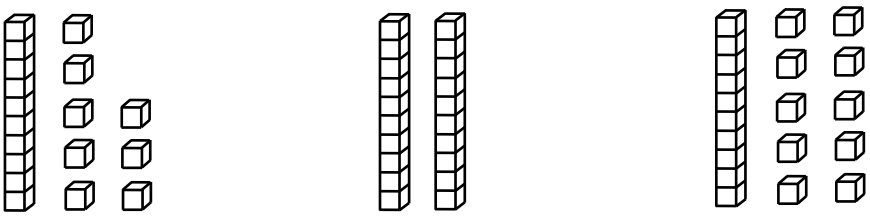

Different Answers

I think of an odd number.

My number is less than 17.

12 is less than my number.

What could my number be?

Different Answers

I think of a number.

My number is 10 more than an even number.

18 is more then my number.

What could my number be?

Spot the Mistakes

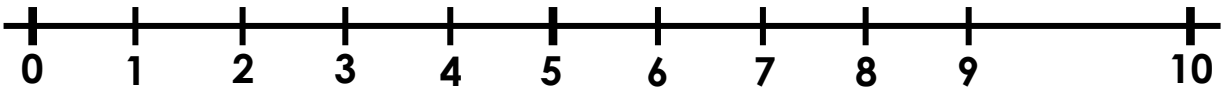

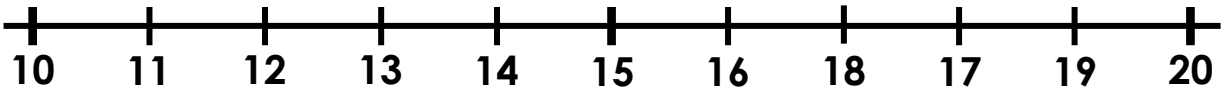

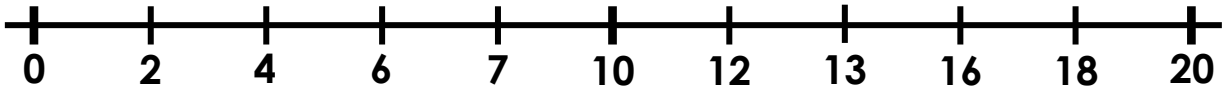

Read the Pictures

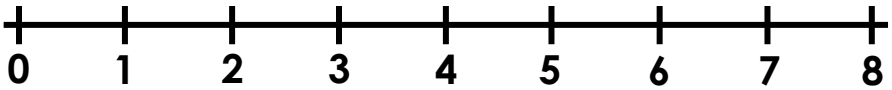

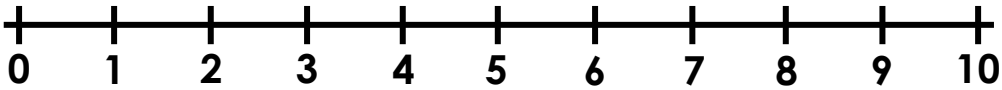

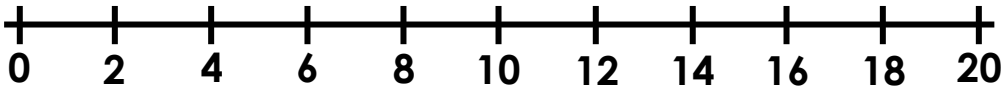

Circle the number that is **half-way.**

Which Answer?

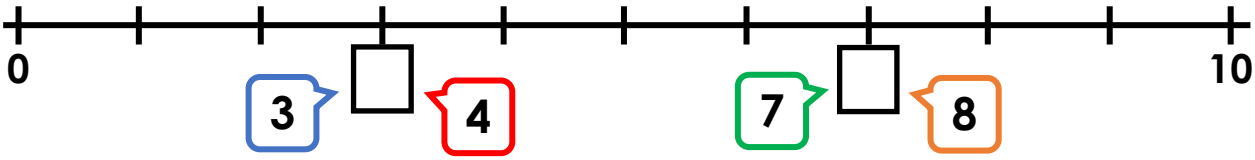

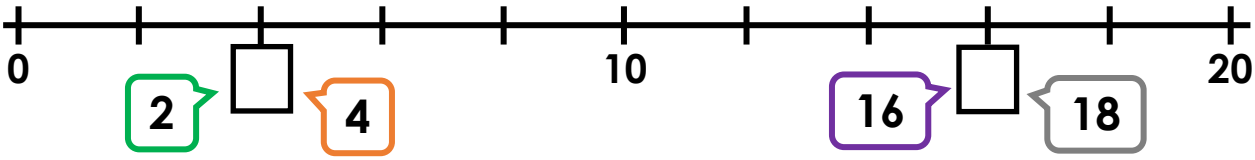

Which Answer?

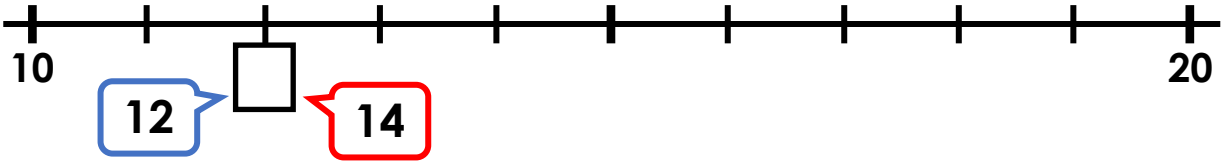

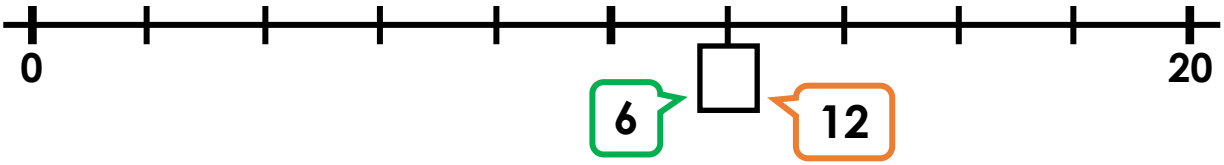

Read the Picture

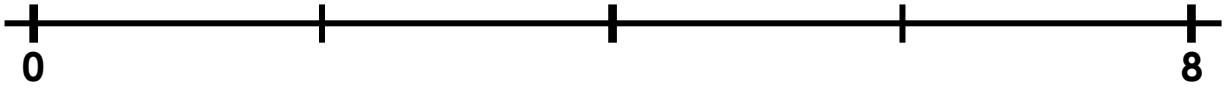

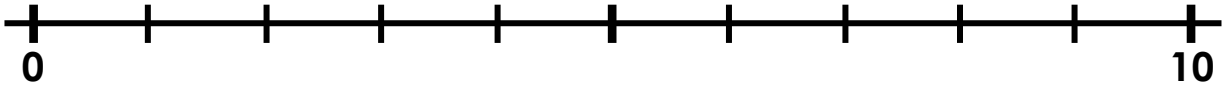

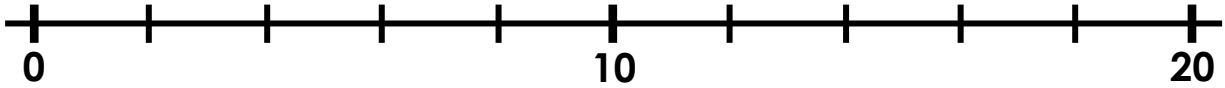

Put **4** on each number line:

What do you notice?

Read the Picture

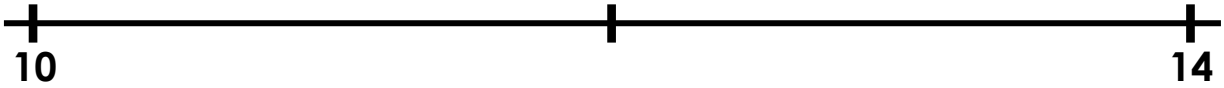

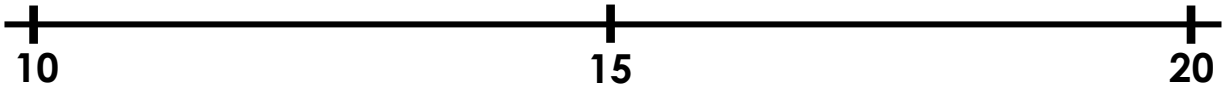

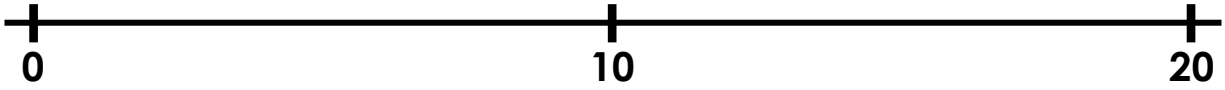

Put **12** on each number line:

Which Answer?

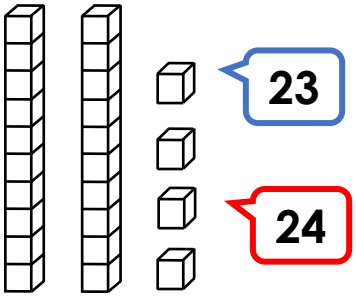

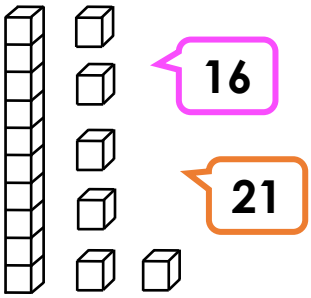

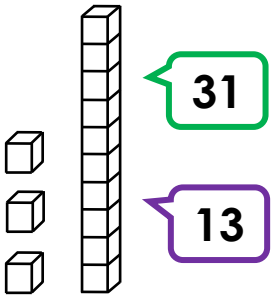

Explain the mistakes.

Read the Pictures

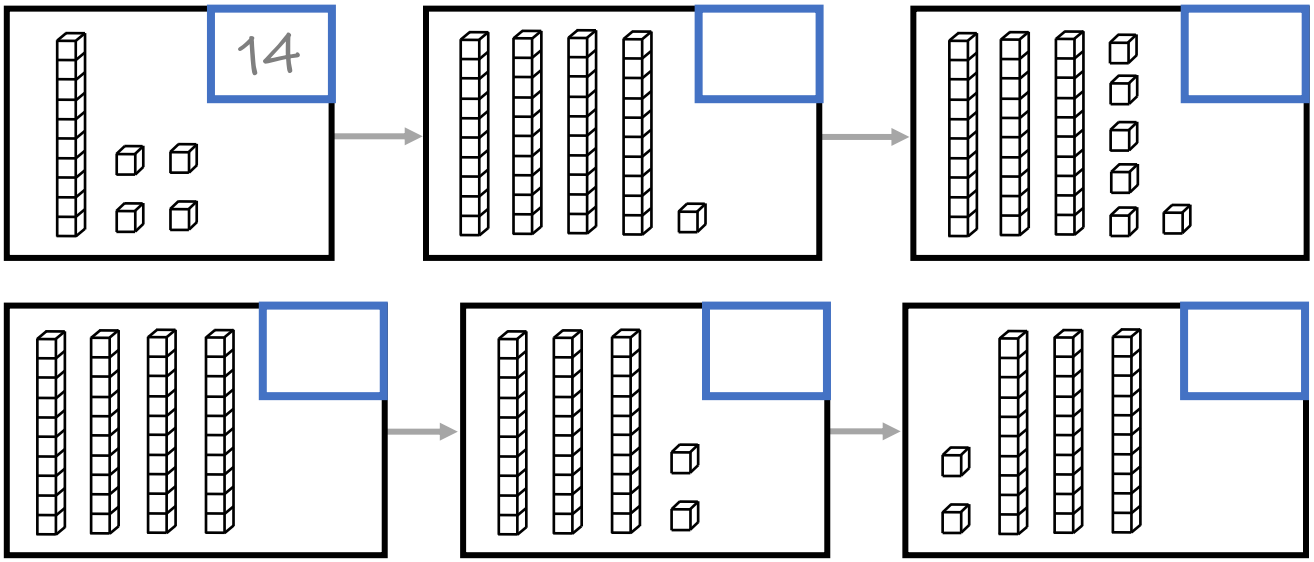

Read the Pictures

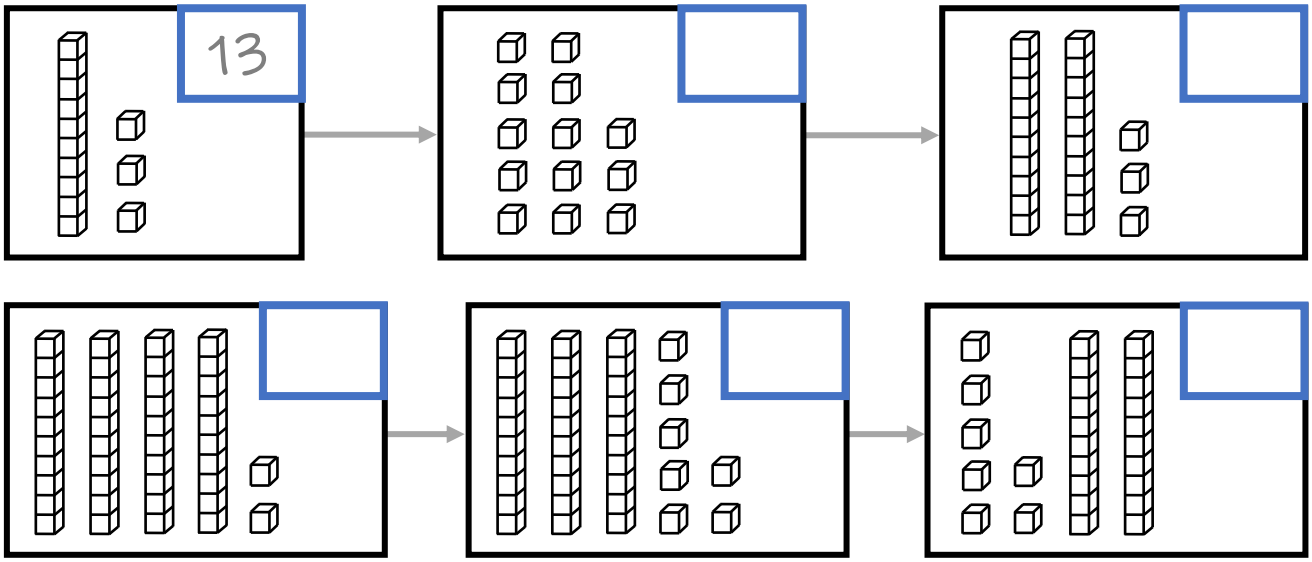

Read the Pictures

Which is **more?** Which is **less?**

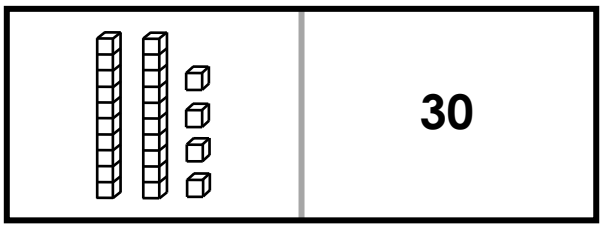

less more

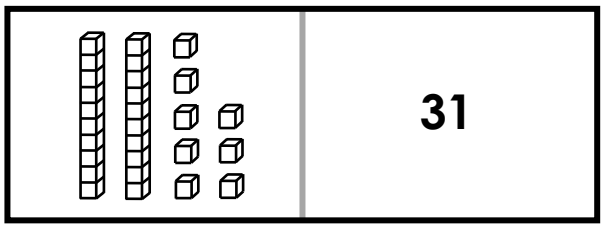

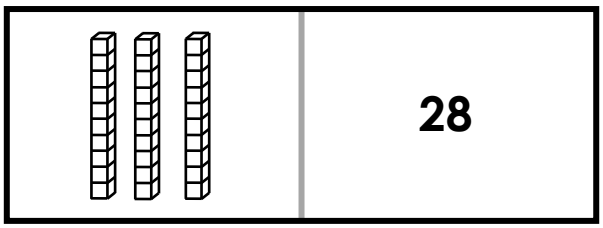

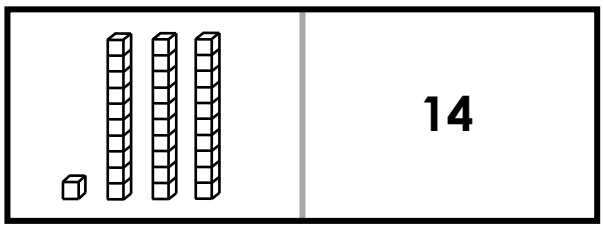

Read the Pictures

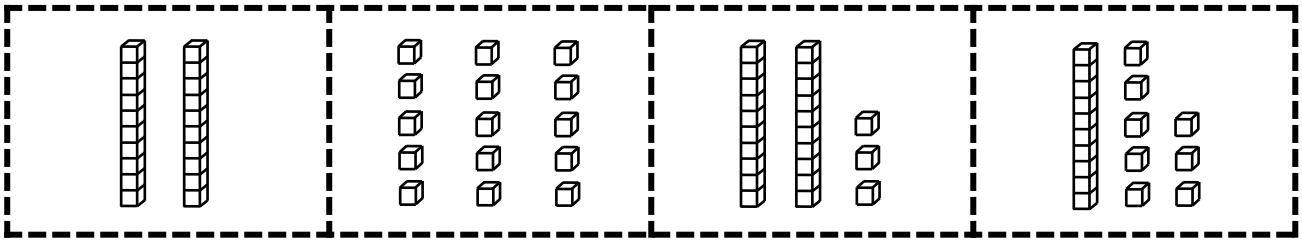

Order from **smallest to largest.**

Read the Pictures

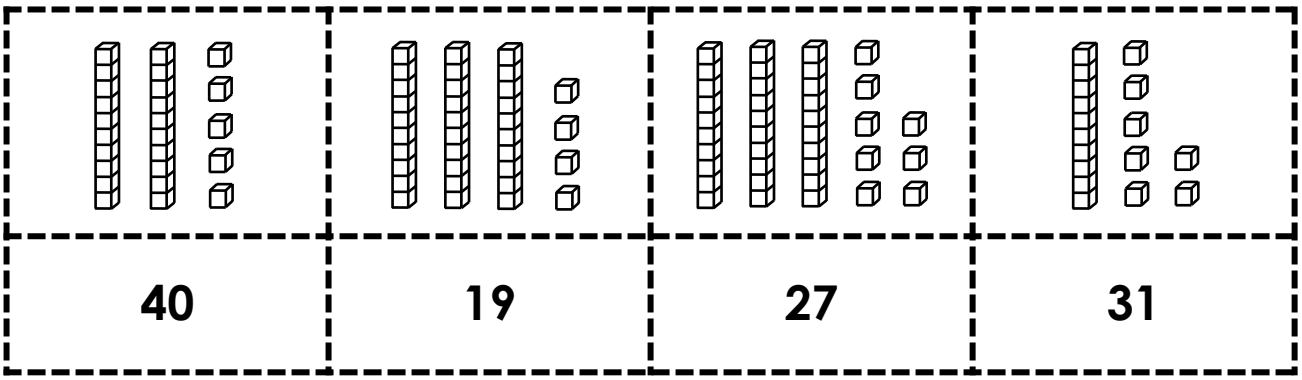

Order the numbers/pictures from **smallest to largest.**

Read the Pictures

Is it 21?	Is it 12?	Is it trash?
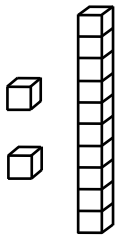	10 + 10 + 1	twenty-one
twenty	10 + 2	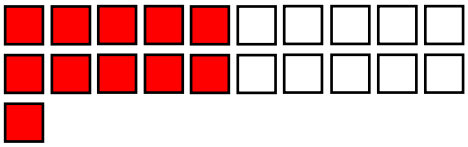
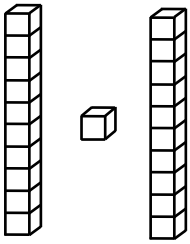	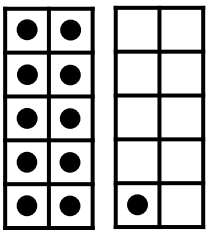	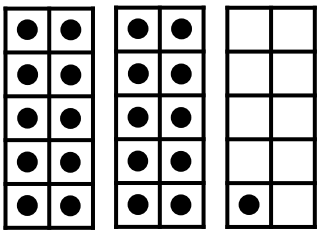
2 + 1	twelve	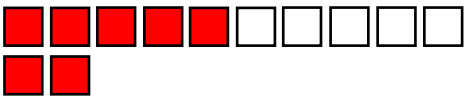
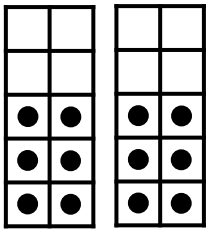	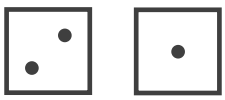	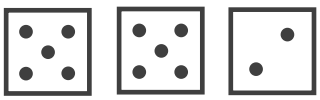

Odd One Out

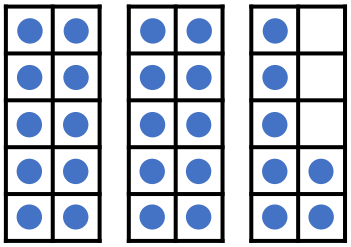

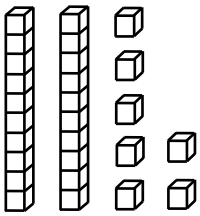

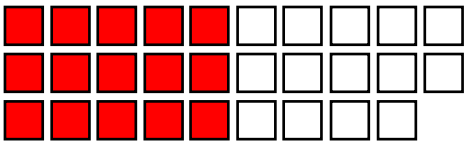

27

Odd One Out

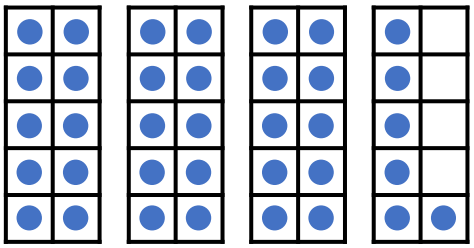

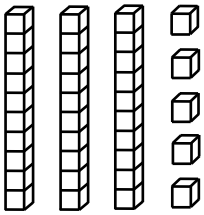

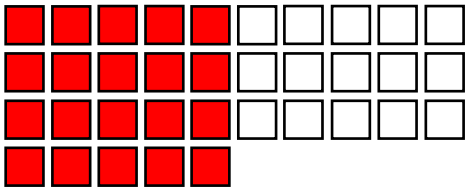

35

Odd One Out

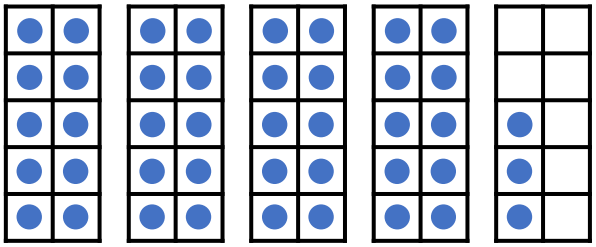

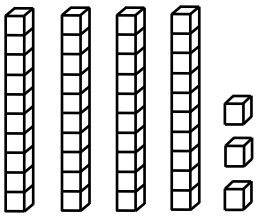

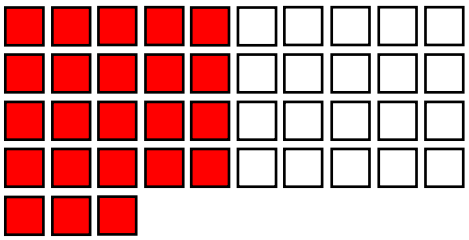

34

Which Answer?

5 + 2

7

52

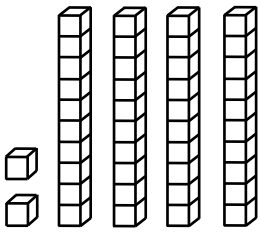

24

42

60 + 3

63

603

Correct or Not Correct? ✓ or ✗

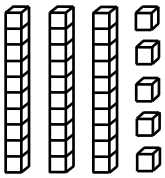

20 + 5

2 + 5

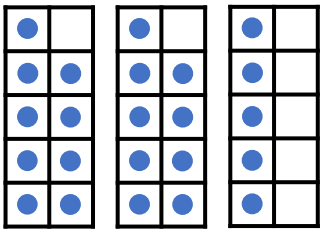

Is it 25?

10 + 10 + 5

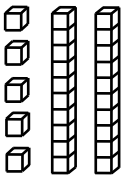

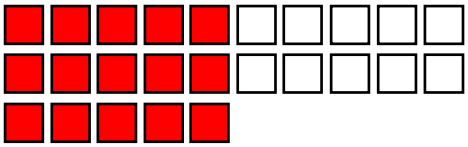

5 + 20

Correct or Not Correct? ✓ or ✗

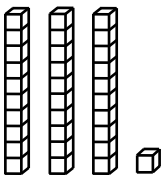

30 + 3

10 + 3

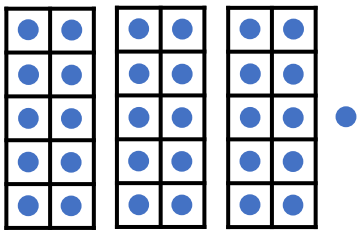

Is it 31?

10 + 10 + 10 + 1

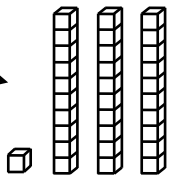

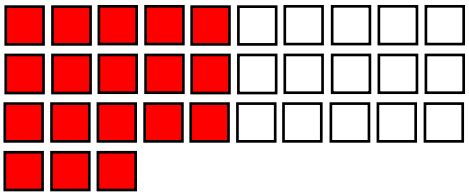

1 + 30

Explain the Mistakes

What is 1 more than 35?

45 34

Correct answer: ☐

What is 1 less than 27?

25 17

Correct answer: ☐

Which Answer?

What is 1 more than 49?

50 410

What is 1 less than 40?

30 49 39

Spot the Pattern

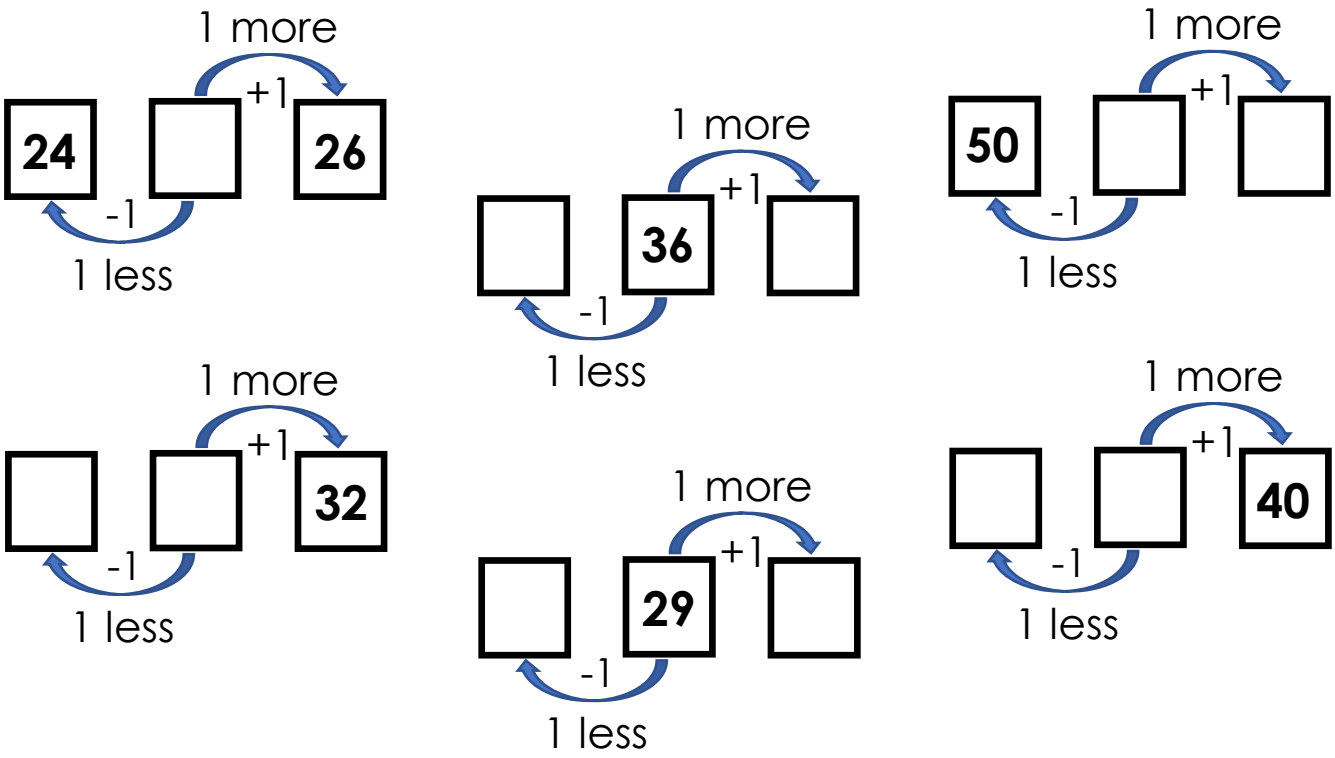

Explain

1	2	3	4	5	6	7	8	9	10
11	12	13	14	15	16	17	18	19	20
21	22	23	24	25	26	27	28	29	30

This is 30

One less than **30** is ☐

The **tens digit** changes from **3** to ☐

The **ones digit** changes from **0** to ☐

Spot the Mistakes

29, 30, 31, 33, 34

37, 38, 39, 310

42, 41, 40, 30

51, 25, 53, 54

32, 31, 30, 39

Fill the Gaps

15		17	18	19	

18	19			22	23

14	13	12			

21	20		18	17	

Fill the Gaps

16		18	19		21

26	27	28			31

22	21	20			17

32	31			28	27

Fill the Gaps

26	27		29		

46			49	50	

31	30			27	26

Fill the Gaps

	38	39			42

	50			53	54

	72	71	70		

Spot the Patterns

*Fill in the **blue boxes.***

1	2	3			6	7			10
11	12			15	16	17	18	19	20
21		23	24	25			28	29	30
31	32	33			36	37	38	39	

Spot the Patterns

*Fill in the **blue boxes.***

1	2	3	4				8	9	10
11	12	13			16	17			20
21	22		24	25				29	
31		33	34	35		37	38	39	40
	42	43		45		47		49	50

Spot the Patterns

*Fill in **only** the **blue boxes.***

1					6	7	8		
	12	13	14					19	
21			24	25	26				30
31	32					37	38	39	40
41			44	45	46				50

Read the Pictures

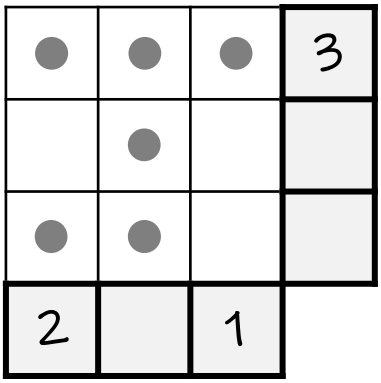

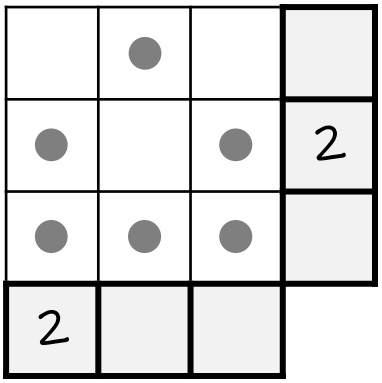

Fill the gaps:

Read the Pictures

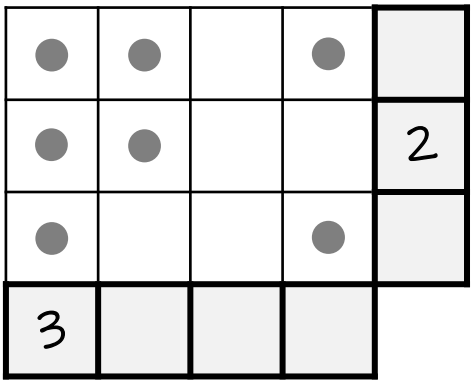

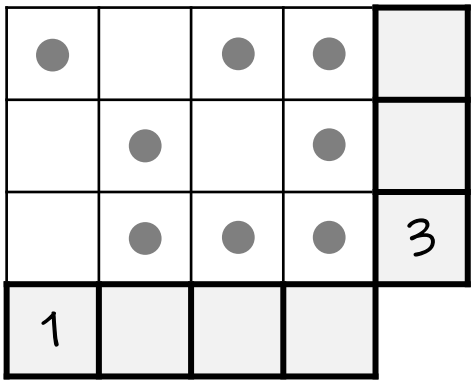

Fill the gaps:

Read the Pictures

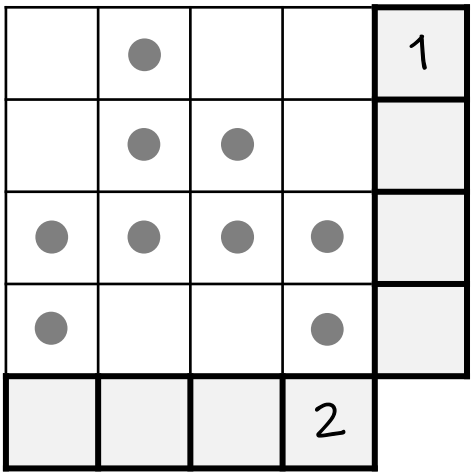

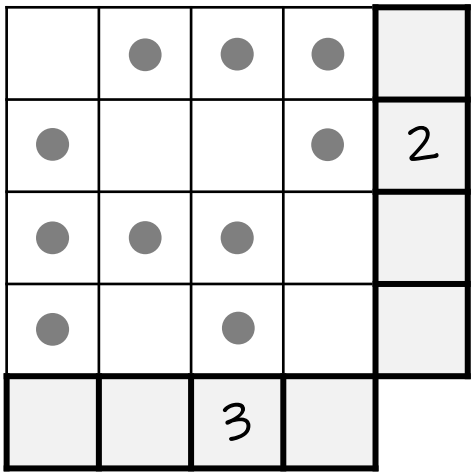

Fill the gaps:

Read the Pictures

Draw the missing dot:

		●	1
●	●	●	3
●			2
2	2	2	

	●		2
●			1
	●	●	2
2	2	1	

Read the Pictures

Draw the missing dots:

	●			2
●		●		2
●		●		3
2	1	3	1	

	●			2
●				2
●				1
●		●	●	2
4	1	1	2	

Spot the Mistake

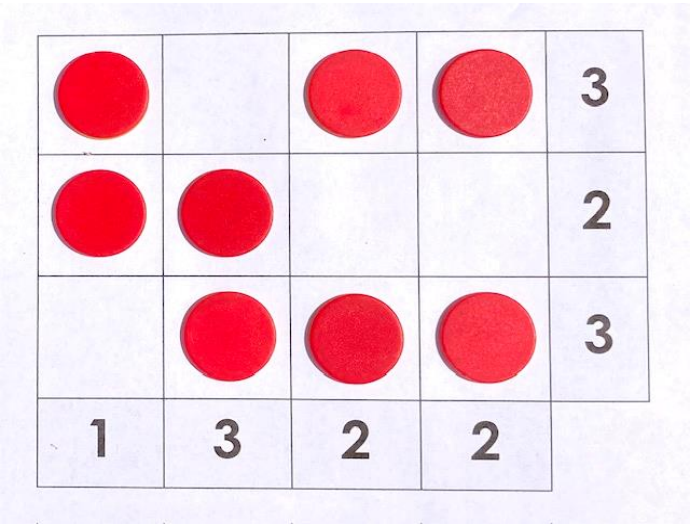

Which counter is in the wrong place?

Where should it be?

Different Ways

Complete using counters. *There are two answers.*

			1
			3
			1
2	2	1	

Drawings of answers:

			1
			3
			1
2	2	1	

			1
			3
			1
2	2	1	

How many counters in total?

Different Ways

Complete using counters. *Do in different ways.*

				2
				1
				3
				3
3	1	3	2	

Drawings of answers:

				2
				1
				3
				3
3	1	3	2	

				2
				1
				3
				3
3	1	3	2	

				2
				1
				3
				3
3	1	3	2	

Explore

Make a question:

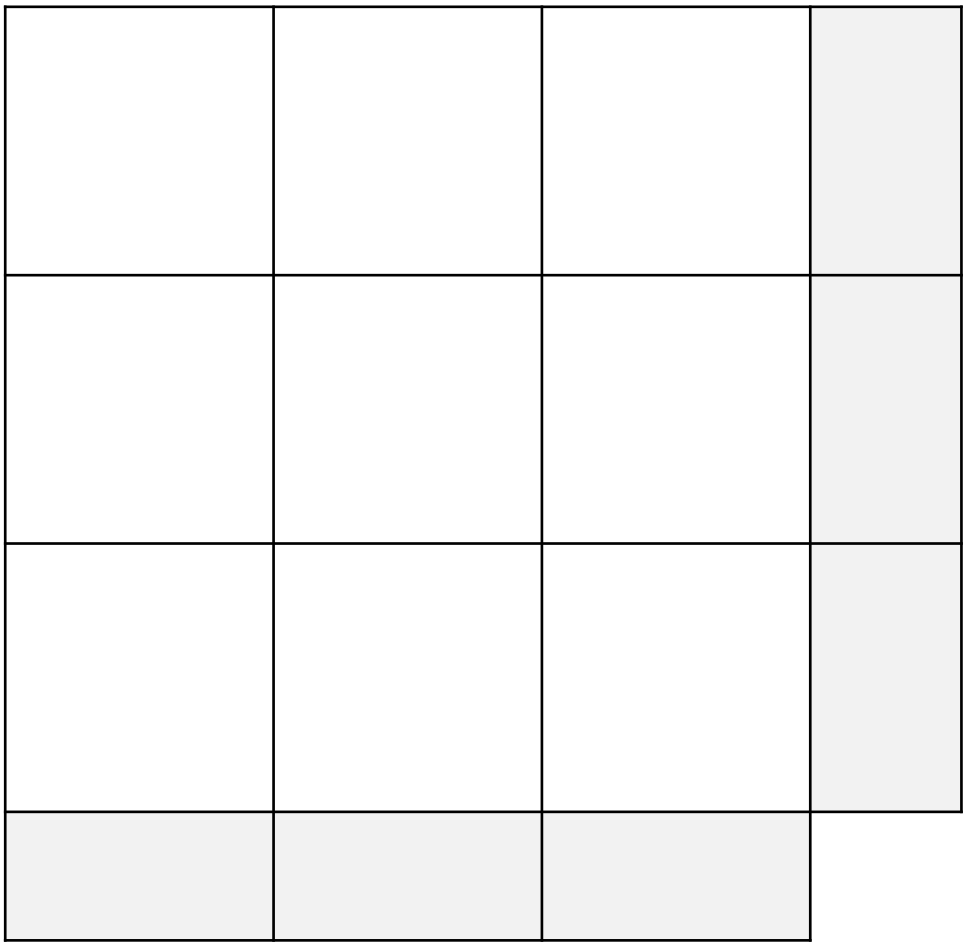

Drawings of answers:

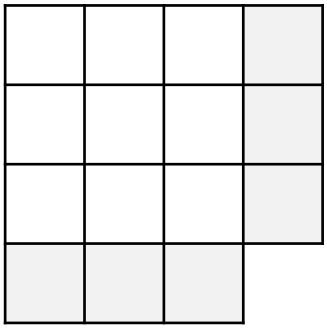

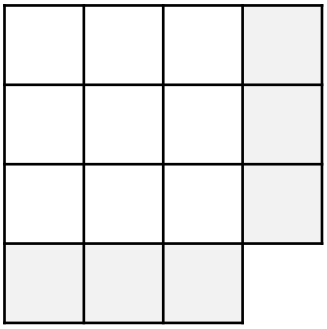

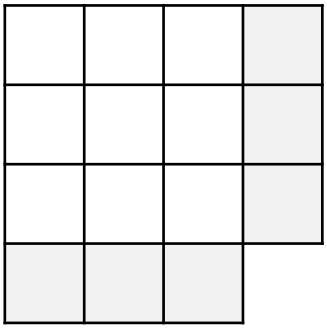

Explore

Make a question:

Drawings of answers:

5-Frames for Problem-Solving

red	blue	green

Explain

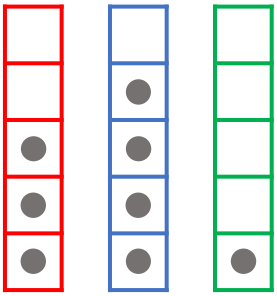

In total, there are ____ dots in the 5-frames.

There are more dots in the ____ than the ____

There are fewer dots in the ____ than the ____

Explain

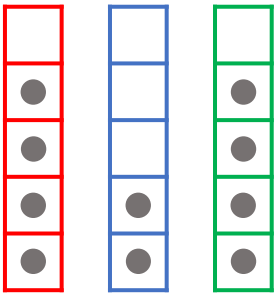

In total, there are ____ dots in the 5-frames.

There are the same number of dots in ____

There are fewer dots in the ____ than the ____

Explain the Mistakes

Put **9 counters** in the 5-frames.

Put **fewer counters** in the **red 5-frame** than the **blue 5-frame**.

Put **at least 1 counter** in each 5-frame.

Mistake A:

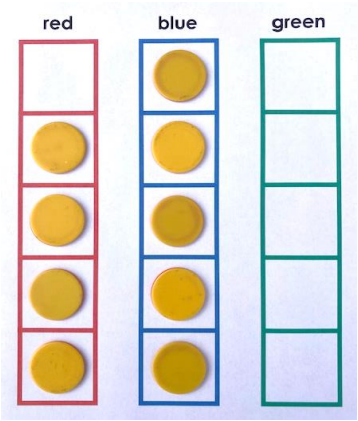

Mistake B:

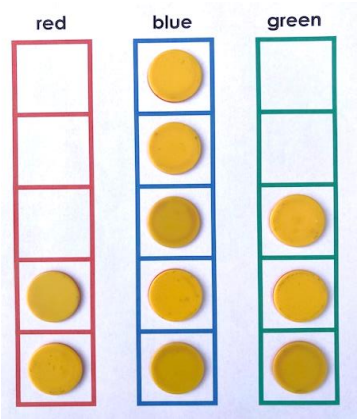

Mistake C:

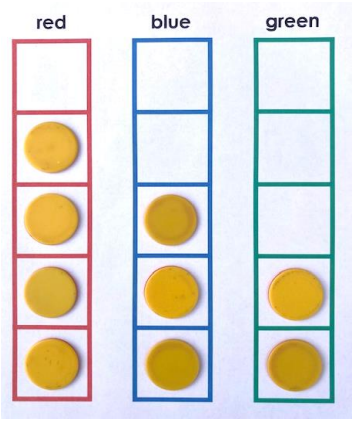

Different Ways

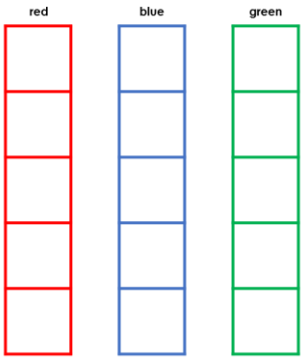

You need counters and these 5-frames.

Put **8 counters** in the 5-frames.

Put **the same** number of counters in the **blue** and the **green** 5-frames.

There are different answers!

Answer 1:

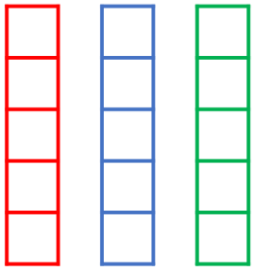

Answer 2:

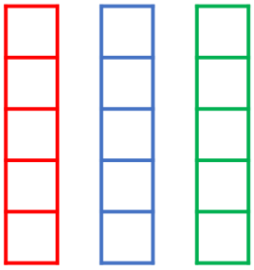

Answer 3:

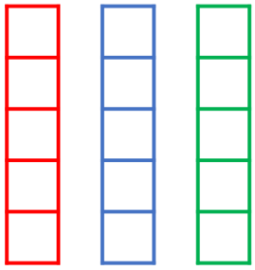

Different Ways

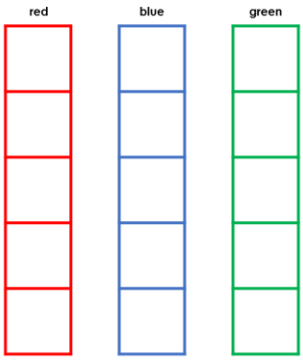

You need counters and these 5-frames.

Put **10 counters** in the 5-frames.

Put **more** counters in the **red** 5-frame than the **blue** 5-frame.

Put **less than 3** counters in the **green** 5-frame.

Answer 1:

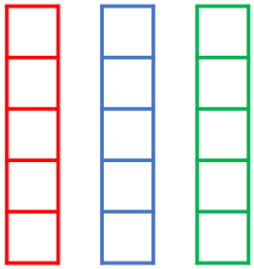

Answer 2:

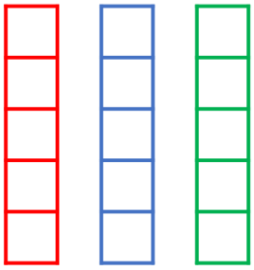

Different Ways

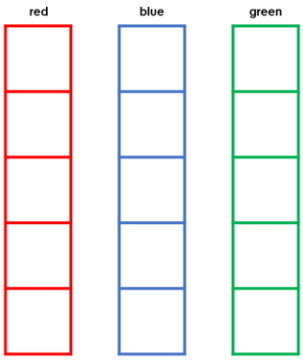

You need counters and these 5-frames.

Put **9 counters** in the 5-frames.

Put **the same** number of counters in the **red** and the **green** 5-frames.

There are different answers!

Answer 1:

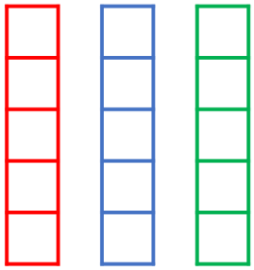

Answer 2:

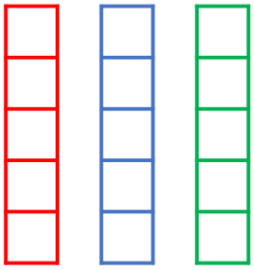

Answer 3:

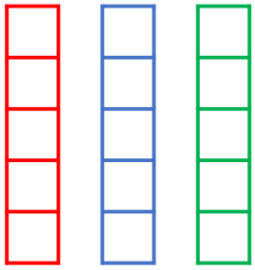

Different Ways

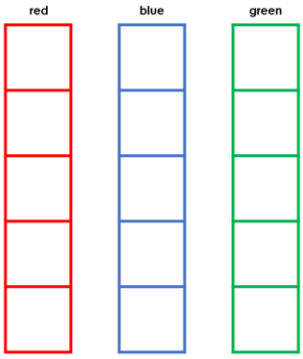

You need counters and these 5-frames.

Put **8 counters** in the 5-frames.

The **green** 5-frame has the **fewest** counters. It is not empty.

There are five answers!

Answer 1:

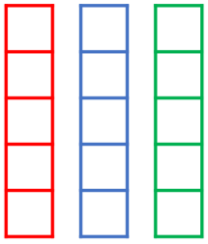

Answer 2:

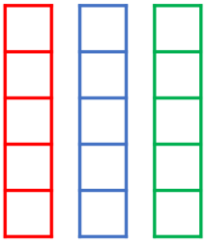

Answer 3:

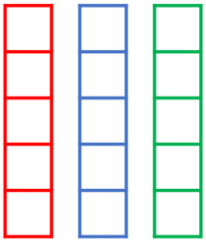

Answer 4:

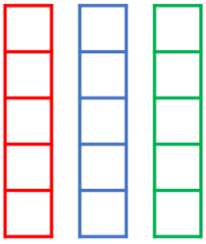

Answer 5:

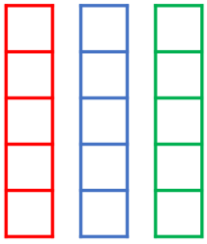

Read the Picture

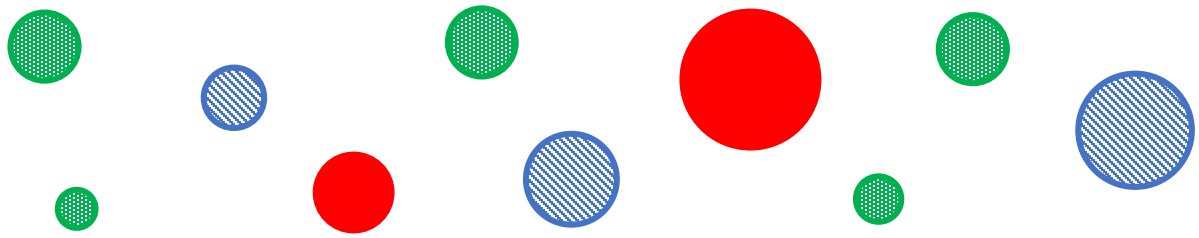

There are more blue circles than _____ circles.

There are less _____ circles than _____ circles.

There are more _____ than _____

red *blue* *green*

Read the Picture

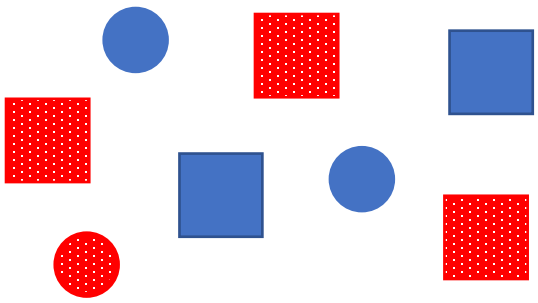

red *blue* *circle* *square*

There are 3 _____

There are 4 _____

There are 5 _____

Read the Picture

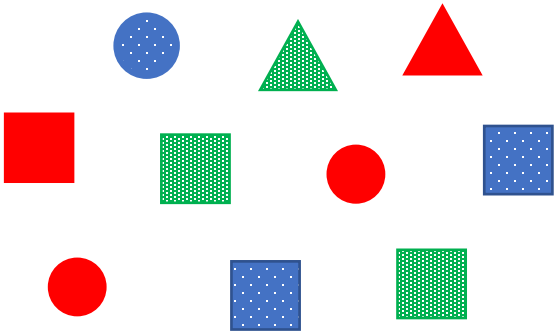

red *blue* *green* *circle* *square* *triangle*

There are 3 _____

There are 4 _____

There are 5 _____

Read the Picture

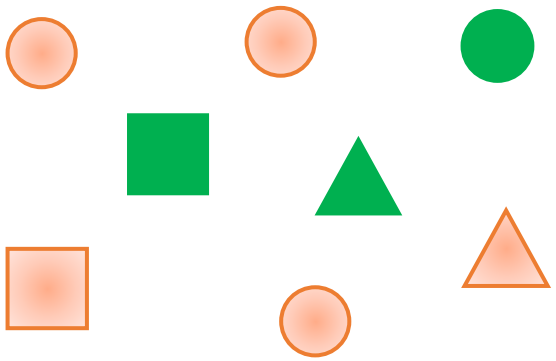

There are ☐ shapes

There are ☐ green shapes

There are ☐ squares ☐

There are ☐ circles ○

Agree or Disagree? ✓ or ✗

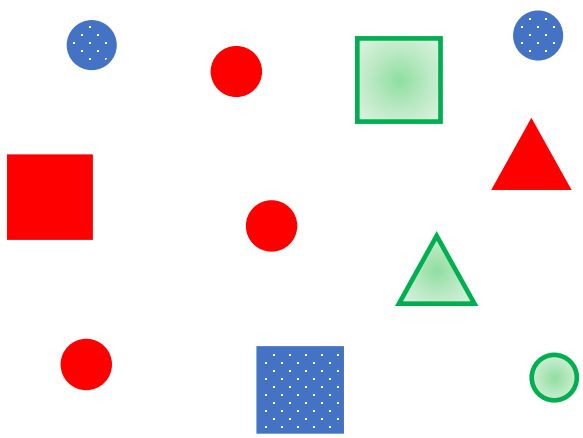

more circles than squares

11 shapes

More red circles than green shapes

Read the Pictures

☐ shapes in total

☐ red shapes

☐ squares

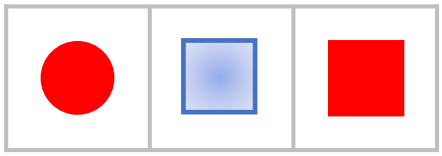

☐ shapes in total

☐ blue shapes

☐ squares

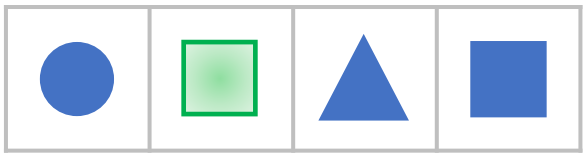

Explore

4 shapes in total.
2 blue shapes.
3 circles.

Extend: *find different answers!*

---

4 shapes in total.
1 red shape.
2 squares.

Extend: *find different answers!*

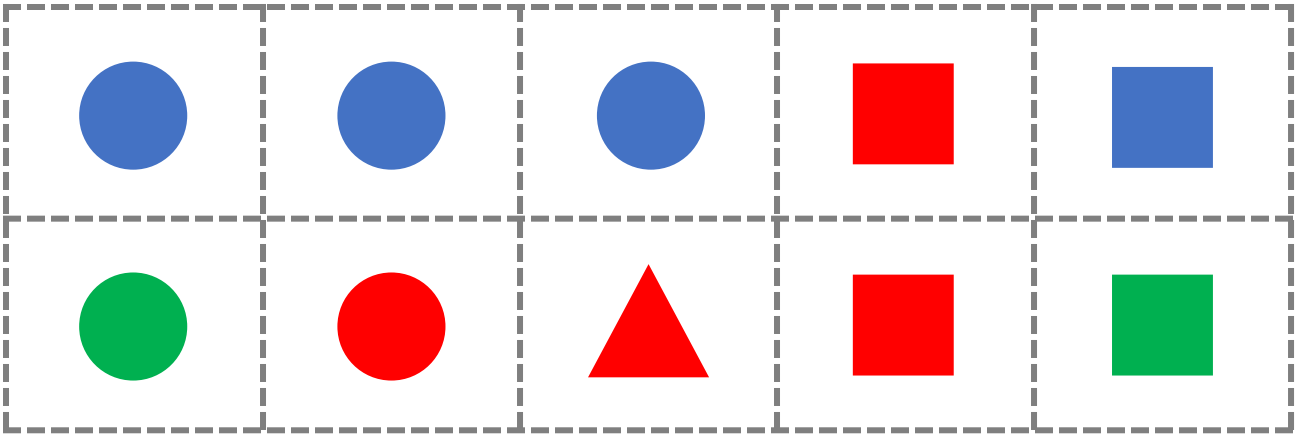

Finish the Pictures

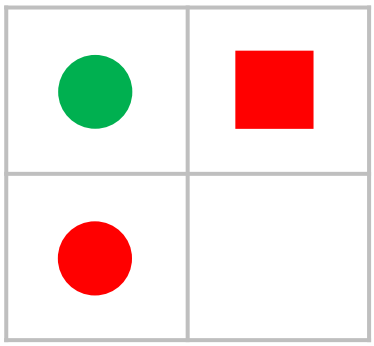

4 shapes in total.
2 green shapes.
3 circles.

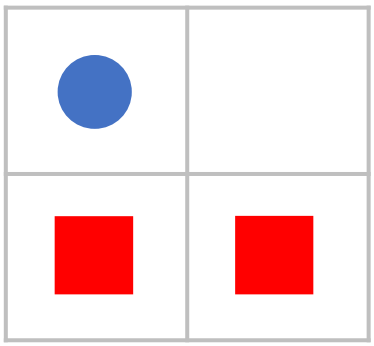

4 shapes in total.
3 red shapes.
2 circles.

Finish the Pictures

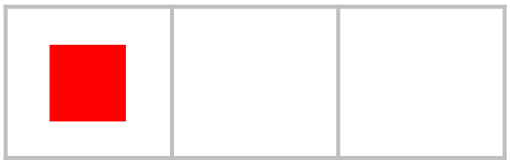

3 shapes in total.
1 red shape.
2 circles.

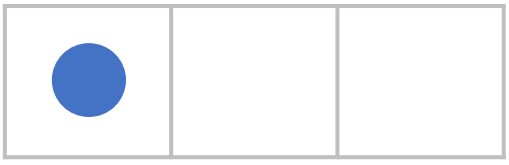

3 shapes in total.
2 blue shapes.
1 square.

Finish the Pictures

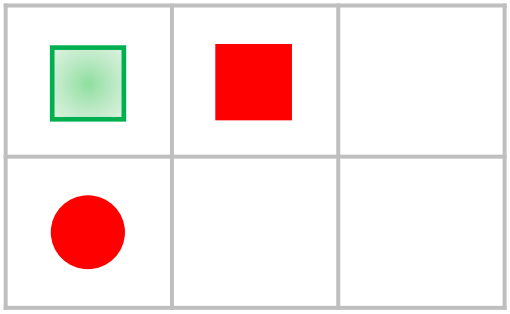

6 shapes in total.
4 red shapes.
3 circles.

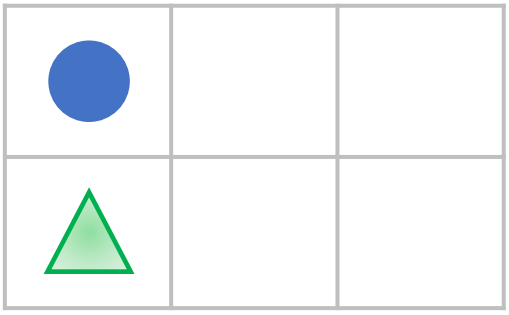

6 shapes in total.
4 blue shapes.
1 square.

Which Answer?

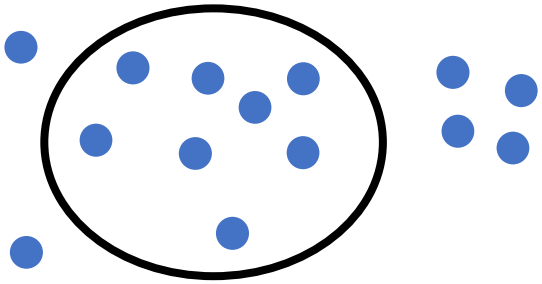

How many dots circled?

Less than 7

7 to 10

More than 10

No counting! *Explain how you know.*

Which Answer?

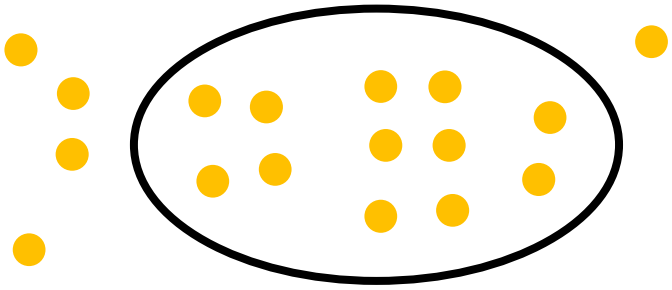

How many dots circled?

Less than 7

7 to 10

More than 10

No counting! *Explain how you know.*

Estimate

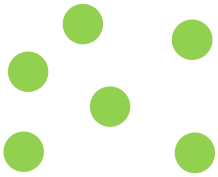

6 green dots.

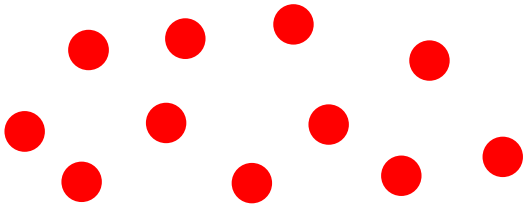

Estimate how many red dots.

Estimate

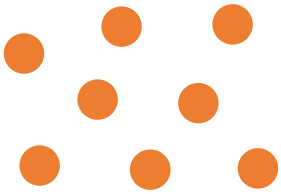

8 orange dots.

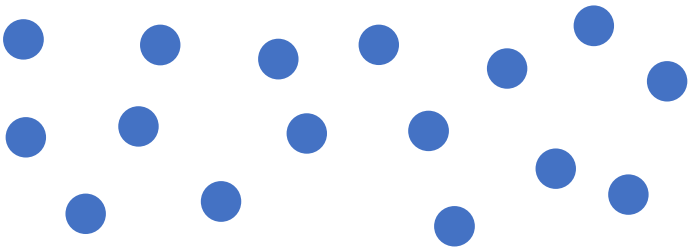

Estimate how many blue dots.

Estimate

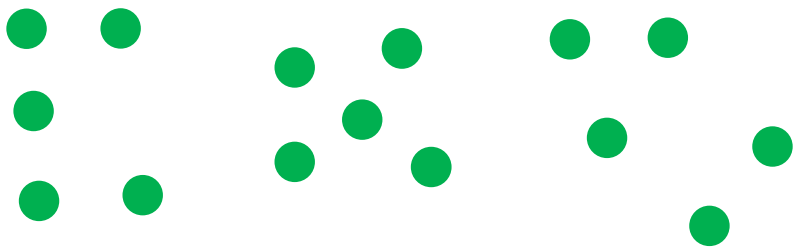

Circle more than 6 and less than 10 without counting.

How do you know?

Estimate

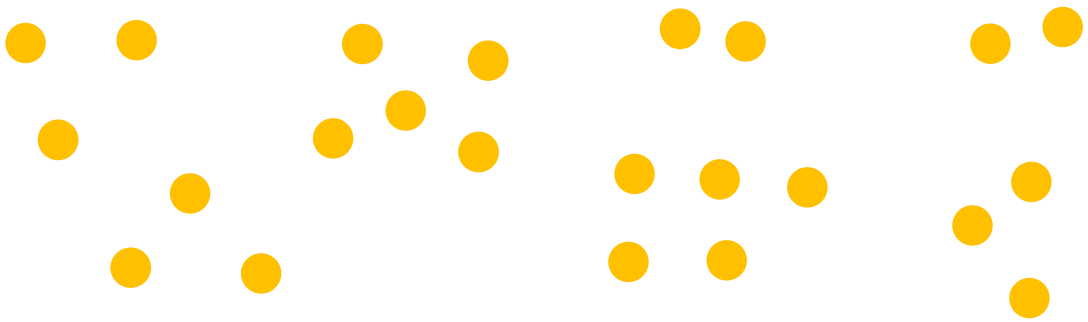

Circle more than 8 and less than 16 without counting.

How do you know?

Estimate

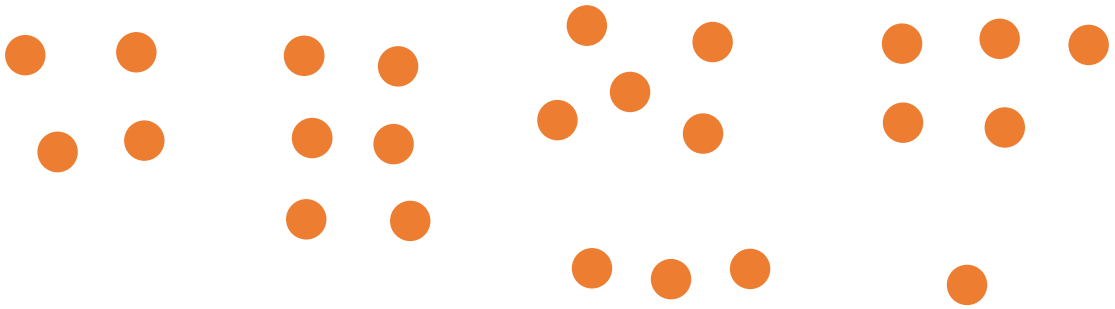

Circle more than 12 and less than 20 without counting.

How do you know?

Estimate

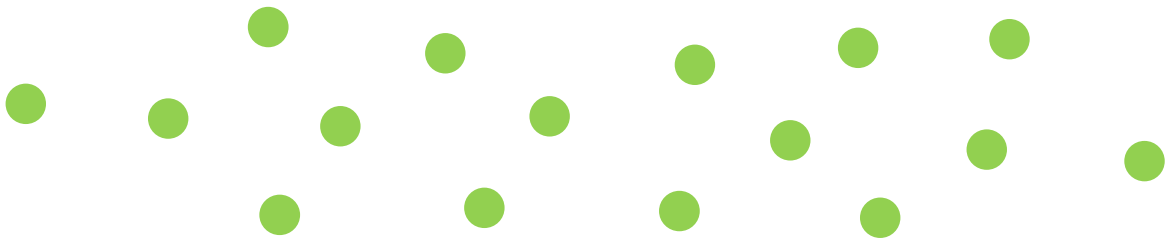

Circle more than 6 and less than 12 without counting.

Count to check.

Estimate

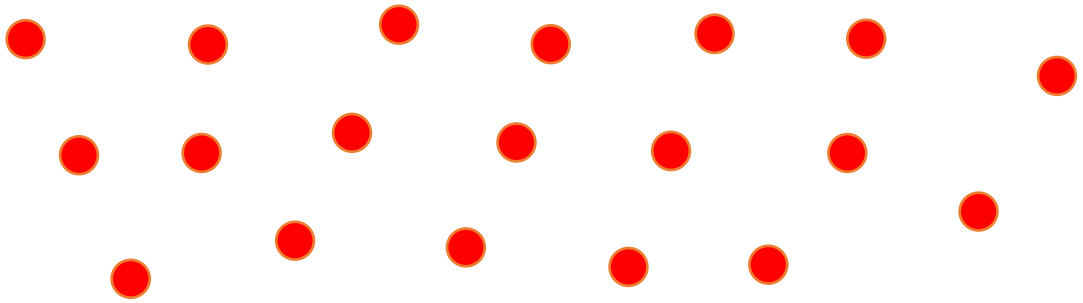

Circle more than 8 and less than 16 without counting.

Count to check.

Estimate

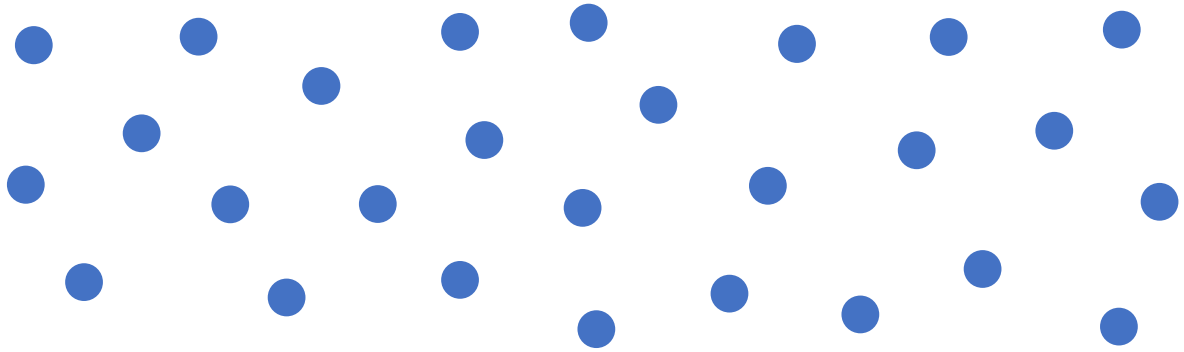

Circle more than 10 and less than 20 without counting.

Count to check.

Agree or Disagree?

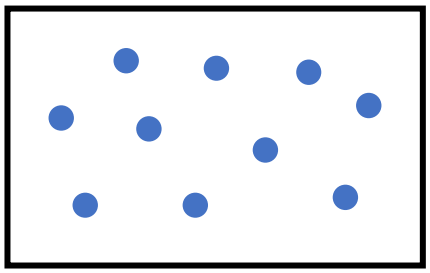

Estimate the number of green dots. **No counting!**

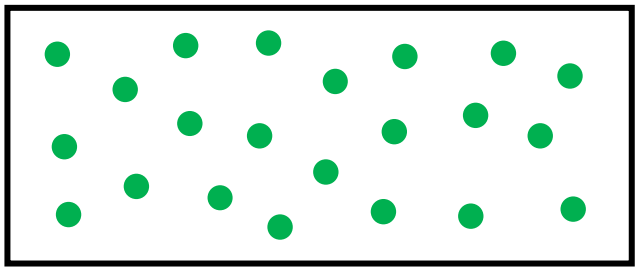

This is 10

✓ or ✗

Lots more green than blue

About 6 more green dots

About 40 green dots

Green about double blue

Read the Pictures

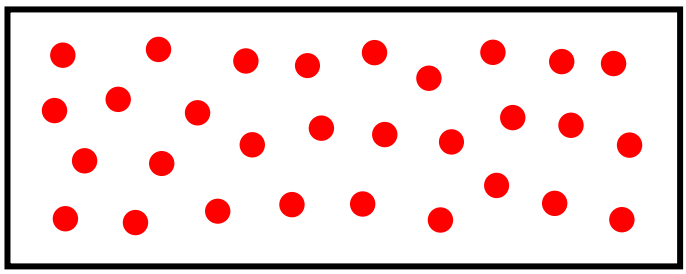

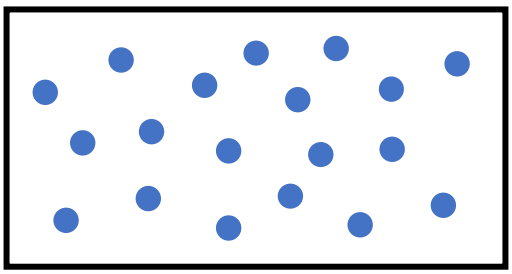

Estimate the number of blue dots. **No counting!**

This is 30

✓ or ✗

About 4 less blue than red

About 10 less blue than red

About 20 less blue than red

Estimate

Choose an answer. **No counting!**
Then, count to check.

It is more than…

It is less than…

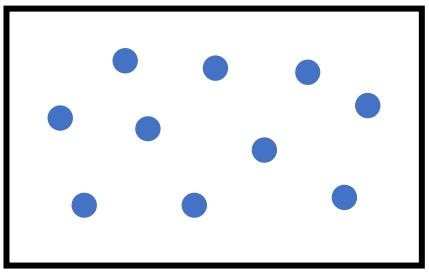

This is 10

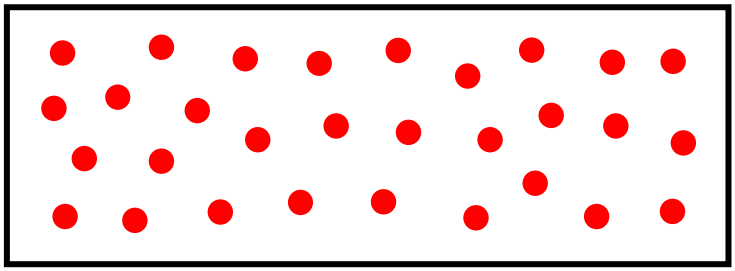

This is 30

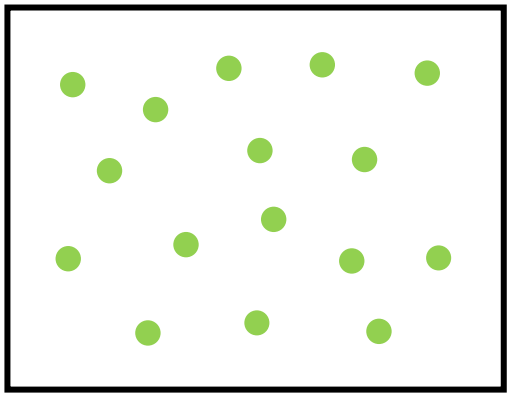

16 **OR** 25

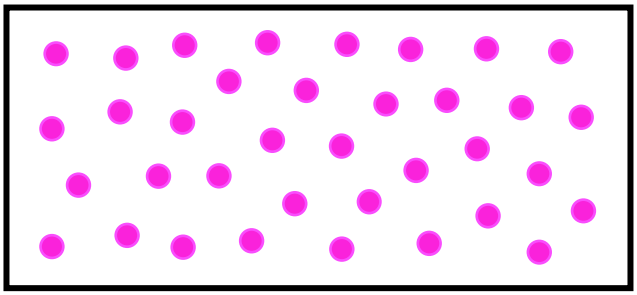

35 **OR** 55

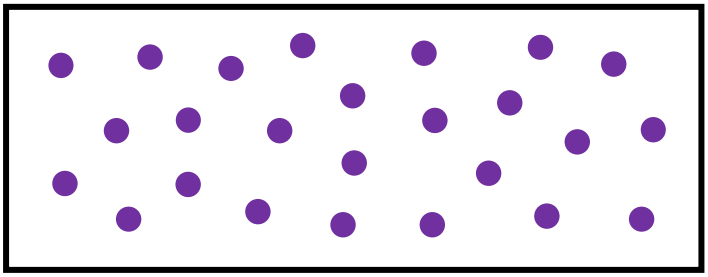

15 **OR** 25

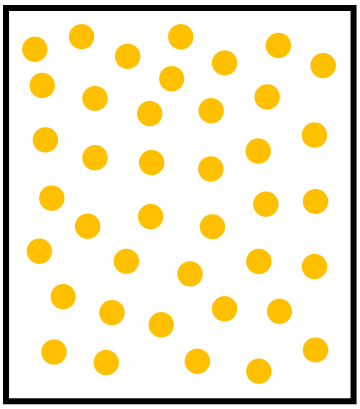

26 **OR** 40

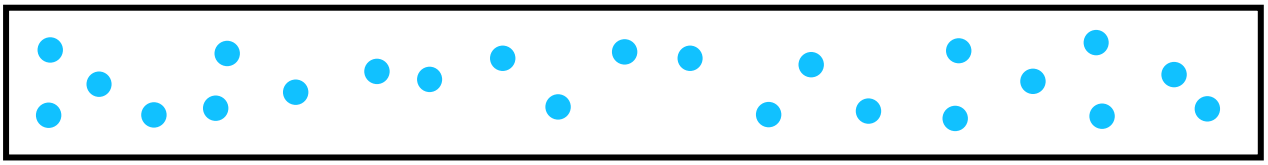

23 **OR** 35

Estimate

Choose an answer. **No counting!**
Then, count to check.

It is more than…

It is less than…

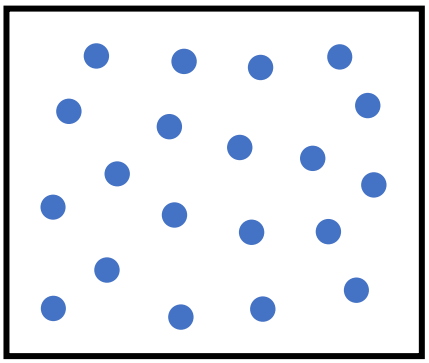

This is 20

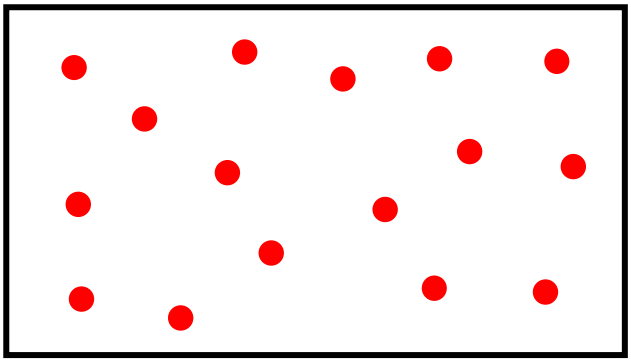

16 **OR** 26

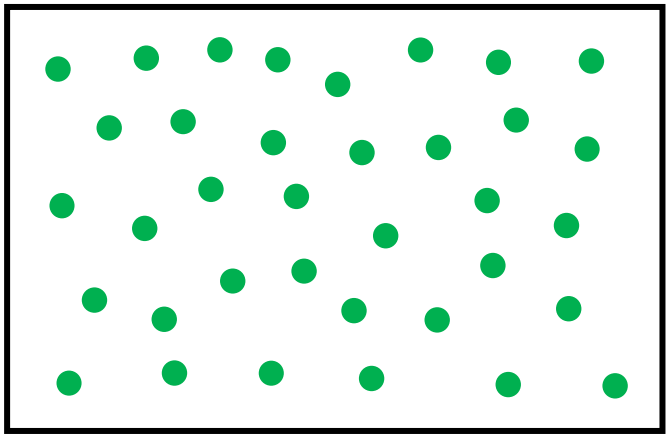

23 **OR** 36

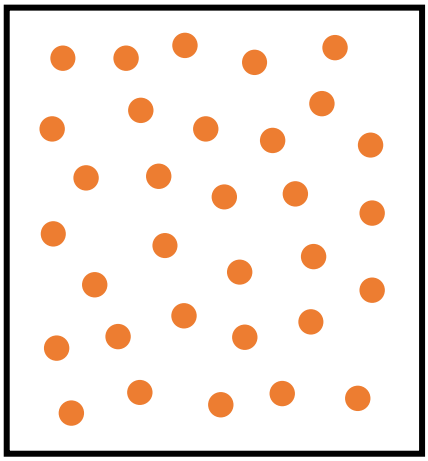

32 **OR** 48

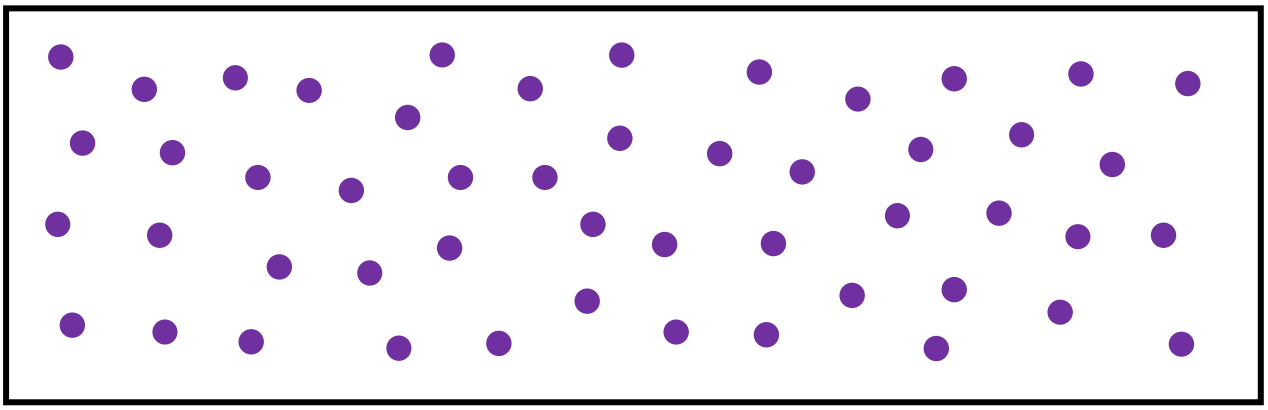

50 **OR** 90