Task A

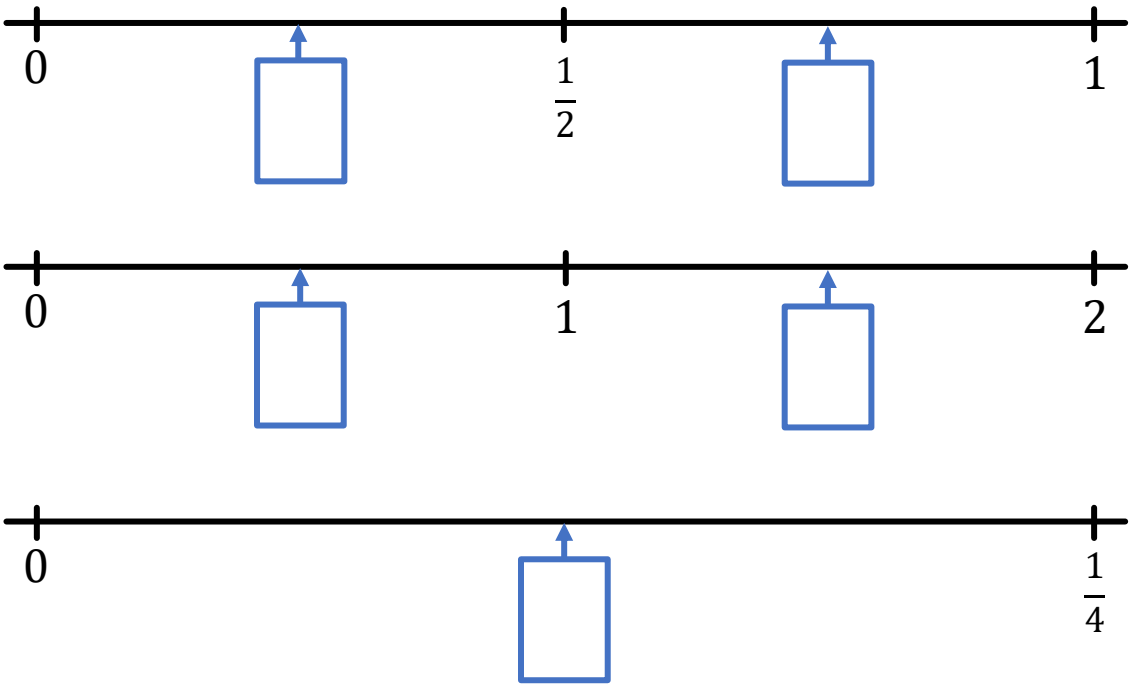

Part A:

Write the **number or fraction** at each arrow.

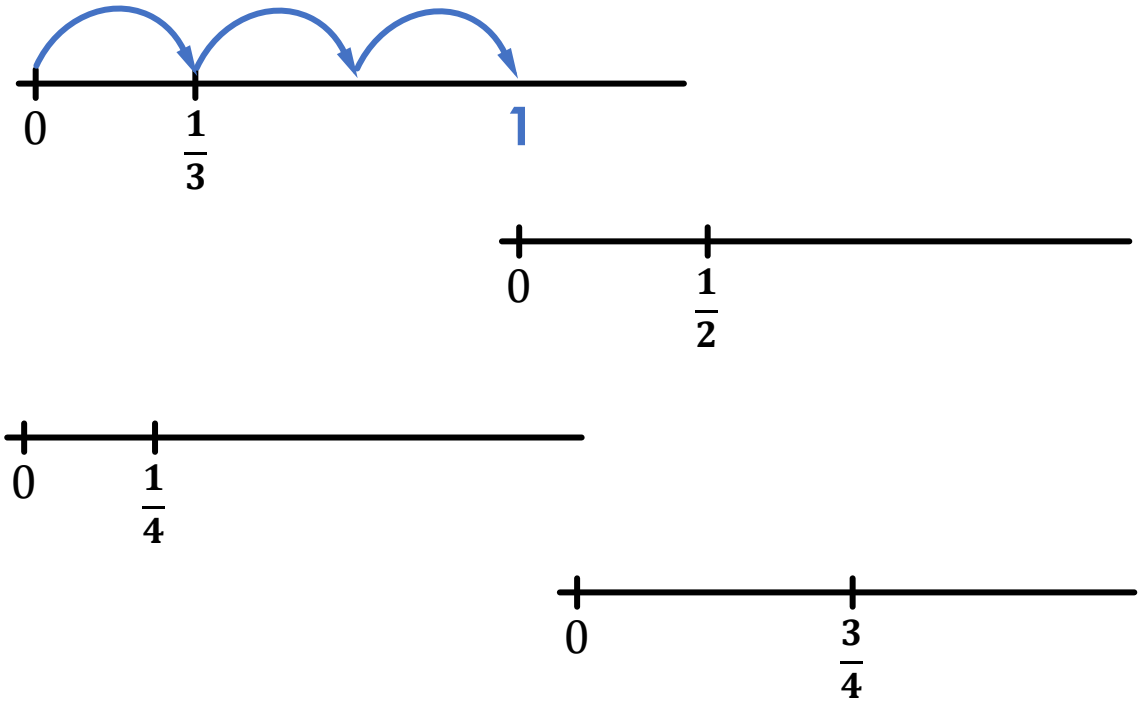

Part B:

Position 1 on each number line. One example has been done.

Task B

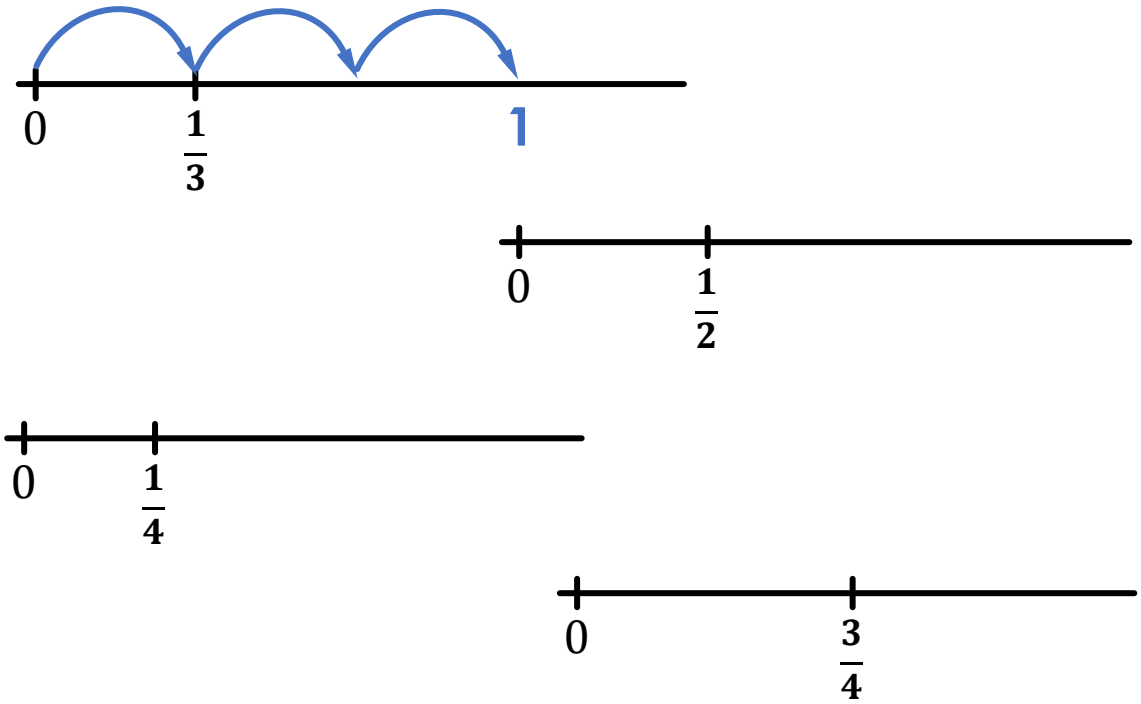

Part A:

Position 1 on each number line. One example has been done.

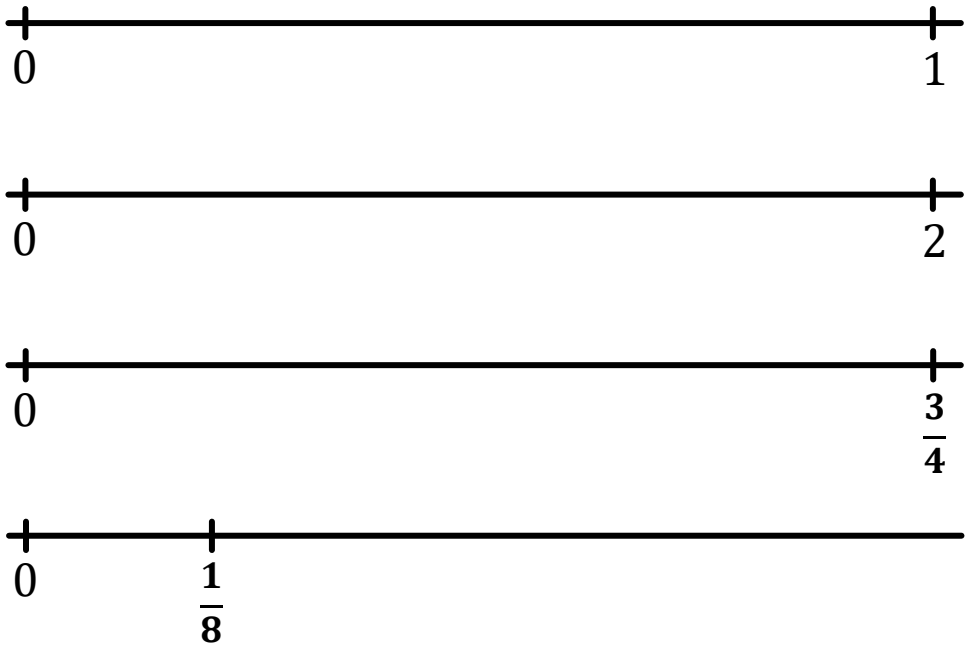

Part B:

Position $\frac{1}{2}$ and $\frac{1}{4}$ on each number line:

Answers

Task A Part A: $\frac{1}{4}$ and $\frac{3}{4}$ $\frac{1}{2}$ and $1\frac{1}{2}$ $\frac{1}{8}$

Task A Part B and Task B Part A:

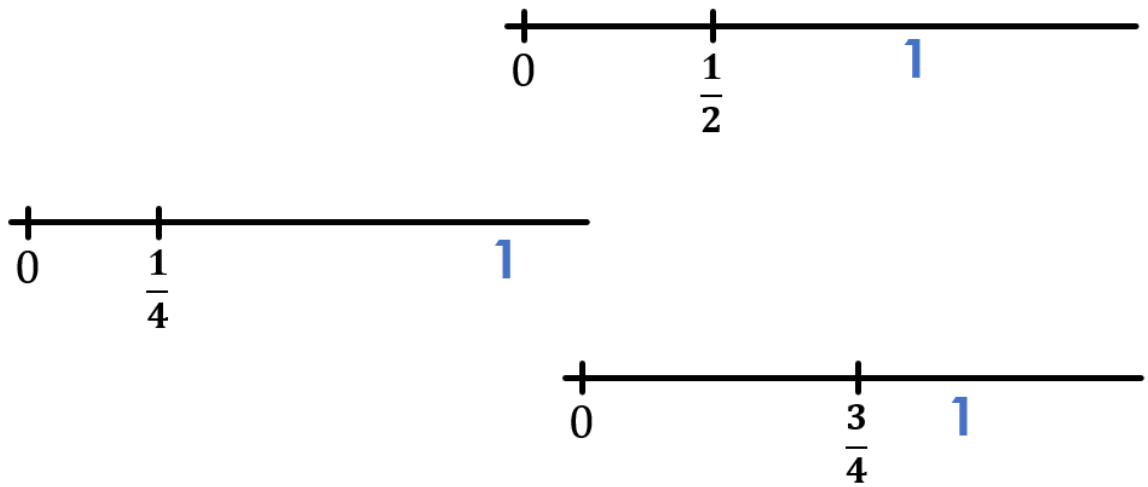

Task B Part B:

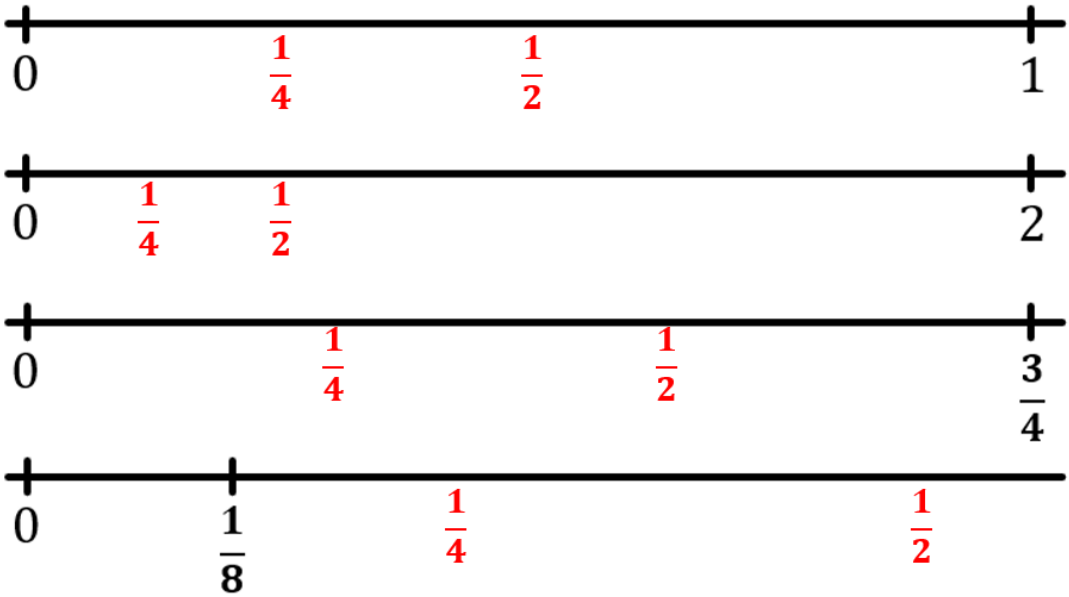